NAME (Print): _____

SIGNATURE: _____

Chemistry 310M/318M
Dr. Brent Iverson
1st Midterm
September 29, 2011

Please print the first three letters of your last name in the three boxes

Please Note: This test may be a bit long, but there is a reason. I would like to give you a lot of little questions, so you can find ones you can answer and show me what you know, rather than just a few questions that may be testing the one thing you forgot. **I recommend you look the exam over and answer the questions you are sure of first**, then go back and try to figure out the rest. Also make sure to **look at the point totals** on the questions as a guide to help budget your time.

You must have your answers written in PERMANENT ink if you want a regrade!!!! This means no test written in pencil or ERASABLE INK will be regraded.

Please note: We routinely xerox a number of exams following initial grading to guard against receiving altered answers during the regrading process.

FINALLY, DUE TO SOME UNFORTUNATE RECENT INCIDENCTS YOU ARE NOT ALLOWED TO INTERACT WITH YOUR CELL PHONE IN ANY WAY. IF YOU TOUCH YOUR CELL PHONE DURING THE EXAM YOU WILL GET A "0" NO MATTER WHAT YOU ARE DOING WITH THE PHONE. PUT IT AWAY AND LEAVE IT THERE!!!

Honor Code

The core values of the University of Texas at Austin are learning, discovery, freedom, leadership, individual opportunity, and responsibility. Each member of the University is expected to uphold these values through integrity, honesty, trust, fairness, and respect toward peers and community.

_____

(Your signature)

Page	Points	
1		(22)
2		(15)
3		(13)
4		(15)
5		(20)
6		(14)
7		(14)
8		(24)
9		(20)
10		(14)
11		(26)
12		(29)
13		(20)
14		(12)
15		(8)
Total		(266)
%		
T Score		
HW		
Total Grade		

(HW score + Exam Grade) ⟹

PERIODIC TABLE OF THE ELEMENTS

▼ Elementary Subatomic Particles

	Electron	Proton	Neutron	Photon	Neutrino
Symbol	e	P	n	γ	ν
Rest mass (kg)	9.1093897(54) x 10^{-31}	1.6726231(10) x 10^{-27}	1.6749286(10) x 10^{-27}	0	= 0
Molar mass (kg/mol)	5.4857990(13) x 10^{-7}	1.0072764770(12) x 10^{-3}	1.0086649041(4) x 10^{-3}	0	= 0
Particle-electron mass ratio	1	1836.152701(37)	1838.683662(40)	0	= 0
Particle-proton mass ratio	5.4461702(31) x 10^{-4}	1	1.0013784049	0	= 0
Particle-neutron mass ratio	5.438673x10^{-4}	0.998624	1	0	= 0
Specific charge (C/kg)	−1.7588196(53) x 10^{11}	9.5788309(29) x 10^{7}	0	0	0
Radius (m)	< 1 x 10^{-18}	8 x 10^{-16}	8 x 10^{-16}	0	= 0
Spin quantum number	1/2	1/2	1/2	1	1/2
Compton wavelength (m)	2.4263105(22) x 10^{-12}	1.32141002(12) x 10^{-15}	1.3195910(12) x 10^{-15}	–	–
Magnetic moment (J/T): μ	928.47701(31) x 10^{-26}	1.41060761(47) x 10^{-26}	0.96623707(40) x 10^{-26}	0	0
In Bohr magnetons: μ/μ_B	1.00115965219(10)	1.52103220(15) x 10^{-3}	1.04187563(25) x 10^{-3}	0	0
In nuclear magnetons: μ/μ_N	1838.282000(37)	2.79284739(463)	1.91304275(45)	0	0

Elementary particles are the fundamental constituents of energy and matter. The positron (e^+) is a positive-energy particle which has the same mass as an ordinary electron. The antineutrino ($\bar{\nu}$) has similar properties as that of a neutrino (ν) except its spin is directed along its direction of motion, whereas the neutrino's spin is always opposite to the direction of motion. Negative beta decay is the transformation of a neutron into a proton, a beta particle (negative electron) and a antineutrino ($n \rightarrow p + e^- + \bar{\nu}$). Positive beta decay involves the transformation of a proton into a neutron, a positron and a neutrino ($p \rightarrow n + \beta^+ + \nu$). The magnetic moment (μ) of a particle can also be expressed as a dimensionless quantity by dividing it with either the Bohr magneton (μ_B = 9.274015(43) x 10^{-24} J/T) or the nuclear magneton (μ_N = 5.0507866(17) x 10^{-27} J/T).

▼ % Ionic Character of a Single Chemical Bond

Difference in Electronegativity	0.1	0.2	0.3	0.4	0.5	0.6	0.7	0.8	0.9	1.0	1.1	1.2	1.3	1.4	1.5	1.6	1.7	1.8	1.9	2.0	2.1	2.2	2.3	2.4	2.5	2.6	2.7	2.8	2.9	3.0	3.1	3.2
% IC (by L. Pauling)	0.2	1.0	2.2	3.9	6.1	8.6	12	15	18	22	26	30	34	39	43	47	51	56	59	63	67	70	73	76	79	82	84	86	88	89	91	92
% IC (by Hanney & Smyth)	1.6	3.3	5.1	7.0	8.9	11	13	15	17	20	22	24	27	29	32	35	37	40	43	46	49	52	55	59	62	65	69	72	76	80	83	87

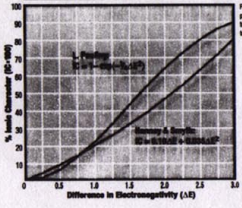

Percent ionic character describes the nature of a bond. Bonds possessing 50% or greater ionic character are commonly termed ionic; bonds with less than 50% ionic character are termed covalent. Pauling's equation was modified by Hanney & Smyth in order to achieve better agreement between experimental and calculated values. Transition from ionic to covalent binding is usually accompanied by a reduction in electrical conductance, melting point and boiling point.

1 IA IA	2 IIA IIA	3 IIIA IIIB	4 IVA IVB	5 VA VB	6 VIA VIB	7 VIIA VIIB	8 VIIIA VIII	9 VIIIA VIII	10 VIIIA VIII	11 IB IB	12 IIB IIB	13 IIIB IIIA	14 IVB IVA	15 VB VA	16 VIB VIA	17 VIIB VIIA	18 VIII 0
1.00794 -259.34 -252.87 0.0899 2.20 13.598 $1s^1$ **1 H** Hydrogen																	4.002602 -272.2(26 atm) -268.93 0.1785 – 24.587 $1s^2$ **2 He** Helium
6.941 180.5 1342 0.534 0.98 5.392 [He]$2s^1$ **3 Li** Lithium	9.012182 1287 2471 1.8477 1.57 9.322 [He]$2s^2$ **4 Be** Beryllium											10.811 2075 4000 2.31 2.04 8.298 [He]$2s^2 2p^1$ **5 B** Boron	12.011 4492* 2.25 2.55 11.260 [He]$2s^2 2p^2$ **6 C** Carbon	14.00674 −210.00 −195.79 1.25046 3.04 14.534 [He]$2s^2 2p^3$ **7 N** Nitrogen	15.9994 −218.79 −182.95 1.429 3.44 13.618 [He]$2s^2 2p^4$ **8 O** Oxygen	18.9984032 −219.62 −188.12 1.69 3.98 17.422 [He]$2s^2 2p^5$ **9 F** Fluorine	20.1797 −248.59 −246.08 0.0002 – 21.564 [He]$2s^2 2p^6$ **10 Ne** Neon
22.989768 97.72 883 0.97 0.93 5.139 [Ne]$3s^1$ **11 Na** Sodium	24.3050 650 1090 1.74 1.31 7.646 [Ne]$3s^2$ **12 Mg** Magnesium											26.981539 660.32 2519 2.702 1.61 5.986 [Ne]$3s^2 3p^1$ **13 Al** Aluminum	28.0855 1414 3250 2.33 1.90 8.151 [Ne]$3s^2 3p^2$ **14 Si** Silicon	30.973762 44.15 277 1.82 2.19 10.486 [Ne]$3s^2 3p^3$ **15 P** Phosphorus	32.066 115.21 444.60 2.07 2.58 10.360 [Ne]$3s^2 3p^4$ **16 S** Sulfur	35.4527 −101.5 −34.04 3.214 3.16 12.967 [Ne]$3s^2 3p^5$ **17 Cl** Chlorine	39.948 −189.35 −185.85 1.784 – 15.759 [Ne]$3s^2 3p^6$ **18 Ar** Argon
39.0983 63.38 759 0.86 0.82 4.341 [Ar]$4s^1$ **19 K** Potassium	40.078 842 1484 1.54 1.00 6.113 [Ar]$4s^2$ **20 Ca** Calcium	44.955910 1541 2830 2.989 1.36 6.54 [Ar]$3d^1 4s^2$ **21 Sc** Scandium	47.88 1668 3287 4.5 1.54 6.82 [Ar]$3d^2 4s^2$ **22 Ti** Titanium	50.9415 1910 3407 5.96 1.63 6.74 [Ar]$3d^3 4s^2$ **23 V** Vanadium	51.9961 1907 2671 7.20 1.66 6.766 [Ar]$3d^5 4s^1$ **24 Cr** Chromium	54.93805 1246 2061 7.47 1.55 7.435 [Ar]$3d^5 4s^2$ **25 Mn** Manganese	55.847 1538 2861 7.86 1.83 7.870 [Ar]$3d^6 4s^2$ **26 Fe** Iron	58.93320 1495 2927 8.92 1.88 7.86 [Ar]$3d^7 4s^2$ **27 Co** Cobalt	58.6934 1455 2913 8.90 1.91 7.635 [Ar]$3d^8 4s^2$ **28 Ni** Nickel	63.546 1084.62 2562 8.94 1.90 7.726 [Ar]$3d^{10} 4s^1$ **29 Cu** Copper	65.39 419.53 907 7.14 20°C 1.65 9.394 [Ar]$3d^{10} 4s^2$ **30 Zn** Zinc	69.723 29.76 2204 5.905 1.81 5.999 [Ar]$3d^{10} 4s^2 4p^1$ **31 Ga** Gallium	72.61 938.25 2833 5.35 2.01 7.899 [Ar]$3d^{10} 4s^2 4p^2$ **32 Ge** Germanium	74.92159 817* 614* 5.727 20°C 2.18 9.81 [Ar]$3d^{10} 4s^2 4p^3$ **33 As** Arsenic	78.96 221 685 4.81 2.55 9.752 [Ar]$3d^{10} 4s^2 4p^4$ **34 Se** Selenium	79.904 −7.2 58.8 3.119 2.96 11.814 [Ar]$3d^{10} 4s^2 4p^5$ **35 Br** Bromine	83.80 −157.36 −153.22 3.74 – 13.999 [Ar]$3d^{10} 4s^2 4p^6$ **36 Kr** Krypton
85.4678 39.31 688 1.532 0.82 4.177 [Kr]$5s^1$ **37 Rb** Rubidium	87.62 777 1382 2.6 0.95 5.866 [Kr]$5s^2$ **38 Sr** Strontium	88.90585 1526 3338 1.22 0.30 6.38 [Kr]$4d^1 5s^2$ **39 Y** Yttrium	91.224 1855 4409 6.49 1.33 6.84 [Kr]$4d^2 5s^2$ **40 Zr** Zirconium	92.90638 2477 4744 8.57 1.6 6.9 [Kr]$4d^4 5s^1$ **41 Nb** Niobium	95.94 2623 4639 10.2 2.16 7.092 [Kr]$4d^5 5s^1$ **42 Mo** Molybdenum	(97.9072) 2157 4265 11.5 1.9 7.28 [Kr]$4d^5 5s^2$ **43 Tc** Technetium	101.07 2334 4150 12.3 2.2 7.37 [Kr]$4d^7 5s^1$ **44 Ru** Ruthenium	102.90550 1964 3695 12.4 2.28 7.46 [Kr]$4d^8 5s^1$ **45 Rh** Rhodium	106.42 1554.9 2963 12.02 2.20 8.34 [Kr]$4d^{10}$ **46 Pd** Palladium	107.8682 961.78 2162 10.5 1.93 7.576 [Kr]$4d^{10} 5s^1$ **47 Ag** Silver	112.411 321.07 767 8.642 1.69 8.993 [Kr]$4d^{10} 5s^2$ **48 Cd** Cadmium	114.818 156.60 2072 7.30 1.78 5.786 [Kr]$4d^{10} 5s^2 5p^1$ **49 In** Indium	118.710 231.93 2602 7.28 1.96 7.344 [Kr]$4d^{10} 5s^2 5p^2$ **50 Sn** Tin	121.757 630.63 1587 6.684 20°C 2.05 8.641 [Kr]$4d^{10} 5s^2 5p^3$ **51 Sb** Antimony	127.60 449.51 988 6.25 2.1 9.009 [Kr]$4d^{10} 5s^2 5p^4$ **52 Te** Tellurium	126.90447 113.7 184.4 4.93 2.66 10.451 [Kr]$4d^{10} 5s^2 5p^5$ **53 I** Iodine	131.29 −111.75 −108.04 5.89 – 12.130 [Kr]$4d^{10} 5s^2 5p^6$ **54 Xe** Xenon
132.90543 28.44 671 1.879 0.79 3.894 [Xe]$6s^1$ **55 Cs** Cesium	137.327 727 1897 3.594 0.89 5.212 [Xe]$6s^2$ **56 Ba** Barium	138.9055 920 3455 6.146 1.10 5.577 [Xe]$5d^1 6s^2$ **57 La** Lanthanum	178.49 2233 4603 13.31 1.3 7.0 [Xe]$4f^{14} 5d^2 6s^2$ **72 Hf** Hafnium	180.9479 3017 5458 16.6 1.5 7.89 [Xe]$4f^{14} 5d^3 6s^2$ **73 Ta** Tantalum	183.84 3422 5555 19.35 2.36 7.98 [Xe]$4f^{14} 5d^4 6s^2$ **74 W** Tungsten	186.207 3186 5596 20.5 1.9 7.88 [Xe]$4f^{14} 5d^5 6s^2$ **75 Re** Rhenium	190.23 3033 5012 22.61 2.2 8.7 [Xe]$4f^{14} 5d^6 6s^2$ **76 Os** Osmium	192.22 2446 4428 22.65 2.20 9.1 [Xe]$4f^{14} 5d^7 6s^2$ **77 Ir** Iridium	195.08 1768.4 3825 21.45 2.28 9.0 [Xe]$4f^{14} 5d^9 6s^1$ **78 Pt** Platinum	196.96654 1064.18 2856 19.31 2.54 9.225 [Xe]$4f^{14} 5d^{10} 6s^1$ **79 Au** Gold	200.59 −38.83 356.72 13.546 2.00 10.437 [Xe]$4f^{14} 5d^{10} 6s^2$ **80 Hg** Mercury	204.3833 304 1473 11.85 2.04 6.108 [Xe]$4f^{14} 5d^{10} 6s^2 6p^1$ **81 Tl** Thallium	207.2 327.46 1749 11.34 2.33 7.416 [Xe]$4f^{14} 5d^{10} 6s^2 6p^2$ **82 Pb** Lead	208.98037 271.40 1564 9.78 2.02 7.289 [Xe]$4f^{14} 5d^{10} 6s^2 6p^3$ **83 Bi** Bismuth	(208.9824) 254 962 9.196 2.0 8.42 [Xe]$4f^{14} 5d^{10} 6s^2 6p^4$ **84 Po** Polonium	(209.9871) 302 337 – 2.2 – [Xe]$4f^{14} 5d^{10} 6s^2 6p^5$ **85 At** Astatine	(222.0176) −71 −61.7 9.73 – 10.748 [Xe]$4f^{14} 5d^{10} 6s^2 6p^6$ **86 Rn** Radon
(223.0197) 27 677 – 0.7 – [Rn]$7s^1$ **87 Fr** Francium	(226.0254) 700 <1140 5.8 0.9 5.279 [Rn]$7s^2$ **88 Ra** Radium	(227.0278) 1051 3198 10.07 1.1 6.9 [Rn]$6d^1 7s^2$ **89 Ac** Actinium	(261.11) – – – – – [Rn]$5f^{14} 6d^2 7s^2$ **104 Unq** Unnilquadium	(262.114) – – – – – [Rn]$5f^{14} 6d^3 7s^2$ **105 Unp** Unnilpentium	(263.118) – – – – – [Rn]$5f^{14} 6d^4 7s^2$ **106 Unh** Unnilhexium	(262.12) – – – – – [Rn]$5f^{14} 6d^5 7s^2$ **107 Uns** Unnilseptium	(265) – – – – – [Rn]$5f^{14} 6d^6 7s^2$ **108 Uno** Unniloctium	(266) – – – – – [Rn]$5f^{14} 6d^7 7s^2$ **109 Une** Unnilennium	(272) – – – – – [Rn]$5f^{14} 6d^8 7s^2$ **110 Uun** Ununnilium								

*Indicates approximate values and/or inconsistent literature data.

The data for this reference guide were obtained from the latest scientific and government sources (IUPAC, CODATA, National Bureau of Standards, etc.). Estimated values and/or inconsistent data are marked with an asterisk (*).

1. Ratio of the average mass per atom of the element to 1/12 of the mass of an atom of ^{12}C. Round brackets indicate atomic weight of the most stable or best known isotope. **2.** Number of protons in the nucleus of each atom of an element. **3.** Number of charges an atom would have in a molecule (or an ionic compound) if electrons were transferred completely. **4.** Names and symbols of elements 104-110 are those recommended by the International Union of Pure and Applied Chemistry (IUPAC)—alternative names have been proposed by other groups. **5.** Distribution of electrons among the various atomic orbitals. **6.** Two older group classifications systems still in use today rely on an A/B coding scheme to categorize periodic properties. Because of the potential for confusion between these two systems (i.e., IVA in one scheme is equal to VIB in the other), IUPAC recommends the use of an unambiguous 1-18 group classification system. **7.** Melting point: temperature at which solid and liquid phases consist in equilibrium. Boiling point: temperature at which the vapor pressure of a liquid is equal to the external atmospheric pressure. Unless otherwise stated values are at 1 atm; SP = sublimation point at 1 atm; TP = triple point. **8.** Mass of the substance divided by its volume (g/cm³ at 20°C for gases: g/L at 0°C, 1 atm). **9.** Relative measure of the attraction of an atom in a chemical bond for the shared electrons. **10.** Minimum energy to remove an electron from an isolated atom in its ground state (1eV = 96.487 kJ/mol).

7 VIIA VIIB
54.93805 1246 2061 7.47 1.55 7.435 [Ar]$3d^5 4s^2$ **25 Mn** Manganese

Atomic Weight[1] (| indicates most stable or best known isotope)
Melting Point[7], °C
Boiling Point[7], °C
Density[8], g/cm³ (gases: g/L at 0°C, 1 atm)
Electronegativity[9]
First Ionization Potential[10], eV
Group Classifications[6]
Atomic Number[2]
Oxidation States[3] (bold indicates most stable state)
Symbol[4] (black = solid, red = gas, blue = liquid, outline = synthetically prepared)
Electronic[5] Configuration
Name[4]

140.115 798 3424 6.770 1.12 5.466 [Xe]$4f^1 5d^1 6s^2$ **58 Ce** Cerium	140.90765 931 3510 6.773 1.13 5.422 [Xe]$4f^3 6s^2$ **59 Pr** Praseodymium	144.24 1016 3065 7.00 1.14 5.489 [Xe]$4f^4 6s^2$ **60 Nd** Neodymium	(144.9127) 1042 3000 7.264 1.13 5.554 [Xe]$4f^5 6s^2$ **61 Pm** Promethium	150.36 1072 1790 7.536 1.17 5.631 [Xe]$4f^6 6s^2$ **62 Sm** Samarium	151.965 822 1596 5.244 1.2 5.666 [Xe]$4f^7 6s^2$ **63 Eu** Europium	157.25 1314 3264 7.901 1.20 6.141 [Xe]$4f^7 5d^1 6s^2$ **64 Gd** Gadolinium	158.92534 1359 3221 8.230 1.2 5.842 [Xe]$4f^9 6s^2$ **65 Tb** Terbium	162.50 1411 2561 8.551 1.22 5.927 [Xe]$4f^{10} 6s^2$ **66 Dy** Dysprosium	164.93032 1472 2694 8.80 1.23 6.018 [Xe]$4f^{11} 6s^2$ **67 Ho** Holmium	167.26 1529 2862 9.066 1.24 6.101 [Xe]$4f^{12} 6s^2$ **68 Er** Erbium	168.93421 1545 1948 9.321 1.25 6.184 [Xe]$4f^{13} 6s^2$ **69 Tm** Thulium	173.04 824 1194 6.966 1.1 6.25394 [Xe]$4f^{14} 6s^2$ **70 Yb** Ytterbium	174.967 1663 3393 9.84 1.27 5.42589 [Xe]$4f^{14} 5d^1 6s^2$ **71 Lu** Lutetium
232.0381 1750 4788 11.72 1.3 6.08 [Rn]$6d^2 7s^2$ **90 Th** Thorium	231.03588 1572 – 15.37 1.5 5.89 [Rn]$5f^2 6d^1 7s^2$ **91 Pa** Protactinium	238.0289 1135 4131 18.95 1.38 6.06 [Rn]$5f^3 6d^1 7s^2$ **92 U** Uranium	(237.0482) 644 3902 19.45 1.36 6.19 [Rn]$5f^4 6d^1 7s^2$ **93 Np** Neptunium	(244.0642) 640 3228 19.816 1.28 5.8 [Rn]$5f^6 7s^2$ **94 Pu** Plutonium	(243.0614) 1176 2607 13.67 1.3 5.993 [Rn]$5f^7 7s^2$ **95 Am** Americium	(247.0703) 1345 – 13.51 1.3 6.02 [Rn]$5f^7 6d^1 7s^2$ **96 Cm** Curium	(247.0703) 1050 – 14.78 1.3 6.23 [Rn]$5f^9 7s^2$ **97 Bk** Berkelium	(251.0796) 900 – – 1.3 6.30 [Rn]$5f^{10} 7s^2$ **98 Cf** Californium	(252.083) 860 – – 1.3 6.42 [Rn]$5f^{11} 7s^2$ **99 Es** Einsteinium	(257.0951) 1527 – – 1.3 6.50 [Rn]$5f^{12} 7s^2$ **100 Fm** Fermium	(258.10) 827 – – 1.3 6.58 [Rn]$5f^{13} 7s^2$ **101 Md** Mendelevium	(259.1009) 827 – – 1.3 6.65 [Rn]$5f^{14} 7s^2$ **102 No** Nobelium	(262.11) 1627 – – – – [Rn]$5f^{14} 6d^1 7s^2$ **103 Lr** Lawrencium

PAPERTECH

Editors: T. K. Varga, M.A.Sc. & C. Bello, M.A.Sc.
Product No. LCH-04F
ISBN 1-55080-073-6

© Papertech Marketing Group Inc., 1994. All Rights Reserved. PERMA-CHARTS® come with a LIFETIME WARRANTY against peeling and delamination. For more information and a complete list of PERMA-CHART® titles see your dealer or write to: Papertech Marketing Group Inc., 163 Buttermill Ave., Unit 12, Concord, Ontario, CANADA L4K 3X8. 1-800-387-3526 (Continental U.S. & Canada). Printed in Canada.

Signature_____ Pg 1 _____(22)

1. (5 points) What is the most important question in Organic Chemistry (Also used as the preferred greeting when you see your organic prof outside of class)?

2. (5 pts each) For the following molecular formulas, draw complete Lewis line structures in which all atoms (even H atoms) are drawn, lines are used as bonds, and all lone pairs are drawn. You must include all formal charges.

A) $(CH_3)_3CCH_2CH_2CO_2H$

(1 pt) How many stereoisomers are possible for this molecule? _____

B) $H_2CCHCH_2CHCH_2$

C) $HOCHClCO_2$

(1 pt) How many stereoisomers are possible for this molecule? _____

3. (4 pts each) Provide an acceptable IUPAC name for the following molecules. You can ignore R and S for this one.

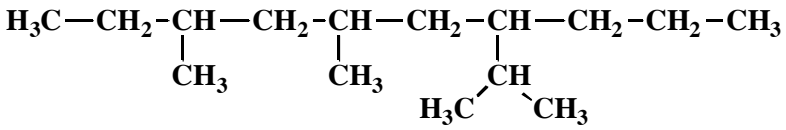

A)

(1 pt) How many stereoisomers are possible for this molecule? _____

_____

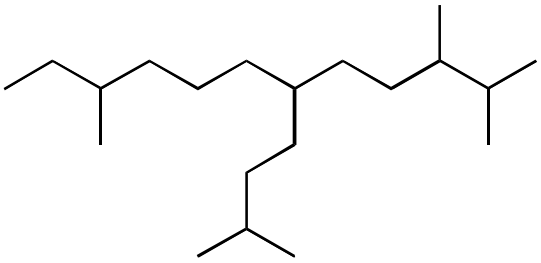

B)

(1 pt) How many stereoisomers are possible for this molecule? _____

_____

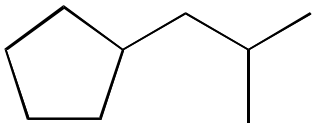

C)

(1 pt) How many stereoisomers are possible for this molecule? _____

_____

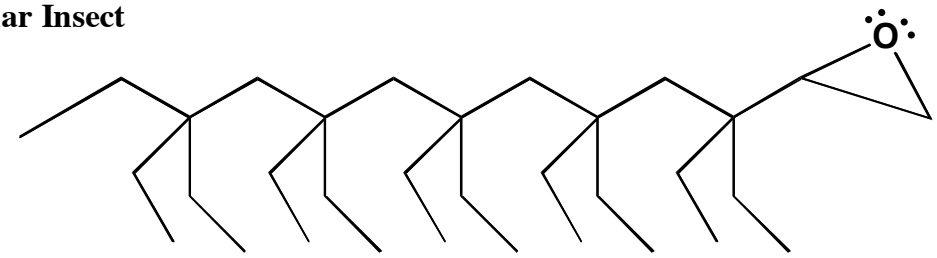

Molecular Insect

(You don't need to name this one!)

5. (3 or 6 pts each) For the following IUPAC names, draw the appropriate line angle drawing.

A) **6-*tert*-butyl-3,4,5-trimethyldecane** (you can ignore R and S for this one)

(1 pt) How many stereoisomers are possible for this molecule? _____

B) ***R*-2,3-dimethylpentane**

C) Draw all the different stereoisomers of ***trans*-1-isopropyl-3-methylcyclohexane**

6. (5 pts each) The following molecules are best represented as the hybrid of contributing structures. **Draw the second important contributing structure** in the space provided, including all lone pairs and formal charges. **For the structure on the left, use arrows to indicate the movement of electrons to give the structure you drew.** Finally, if one of the two contributing structures makes a dominant (major) contribution to the resonance hybrid, **draw a circle around the dominant (major) contributor.** You might want to read these directions again to make sure you know what we want.

A.

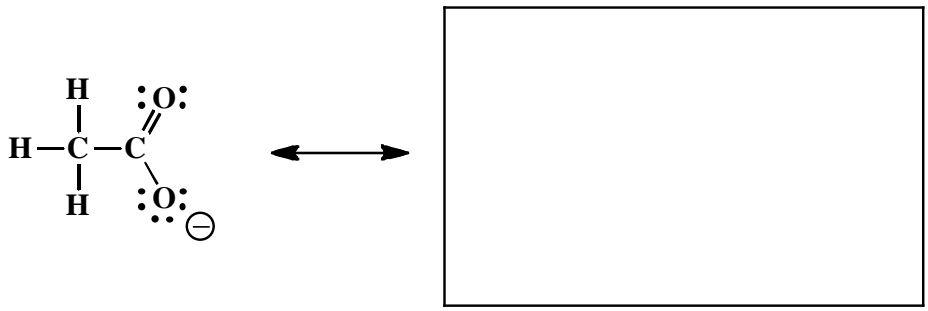

B.

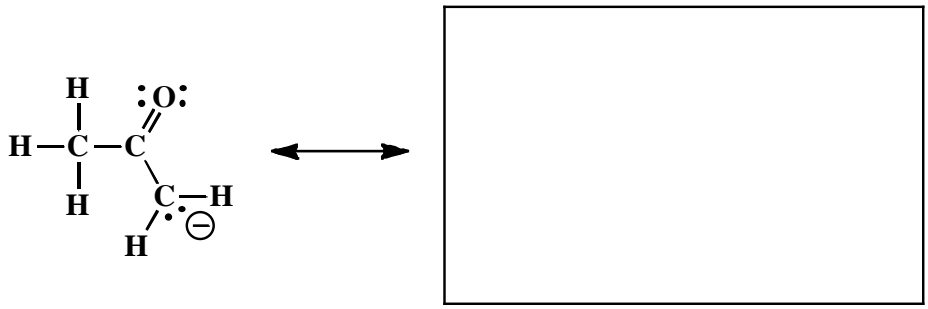

C.

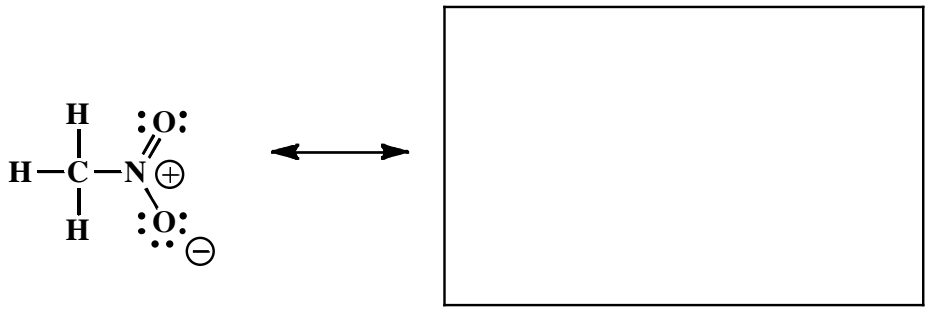

7. (10 pts each) The following molecules are best represented as the hybrid of three contributing structures. **Draw the second and third important contributing structures** in the spaces provided, including all lone pairs and formal charges. **For the two structures on the left in each problem, use arrows to indicate the movement of electrons to give the structures you drew.** There is **no need to draw any circles around any of these contributing strucures**. You might want to read these directions again to make sure you know what we want.

A. *I promised you this one, the contributing structures for an amide bond*

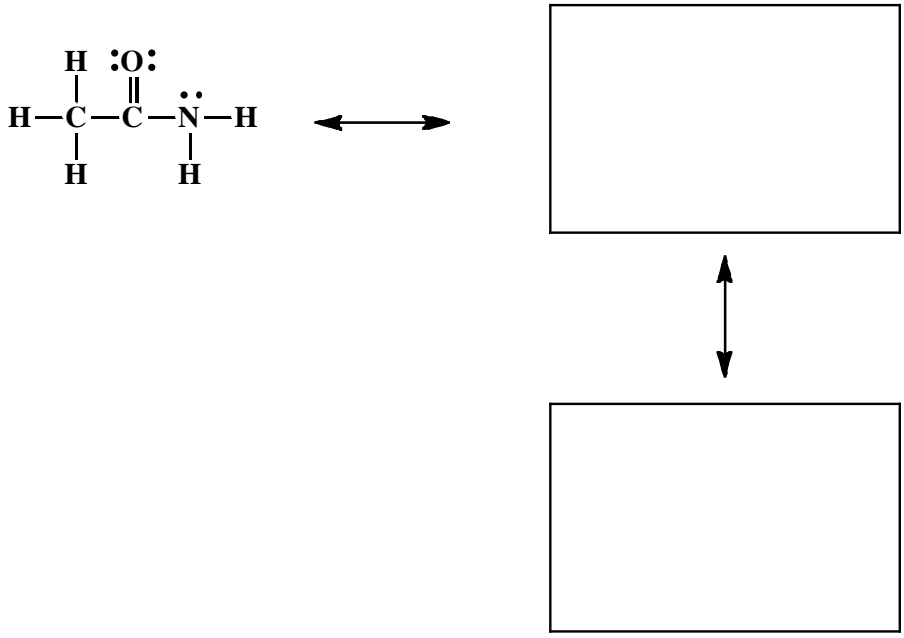

B.

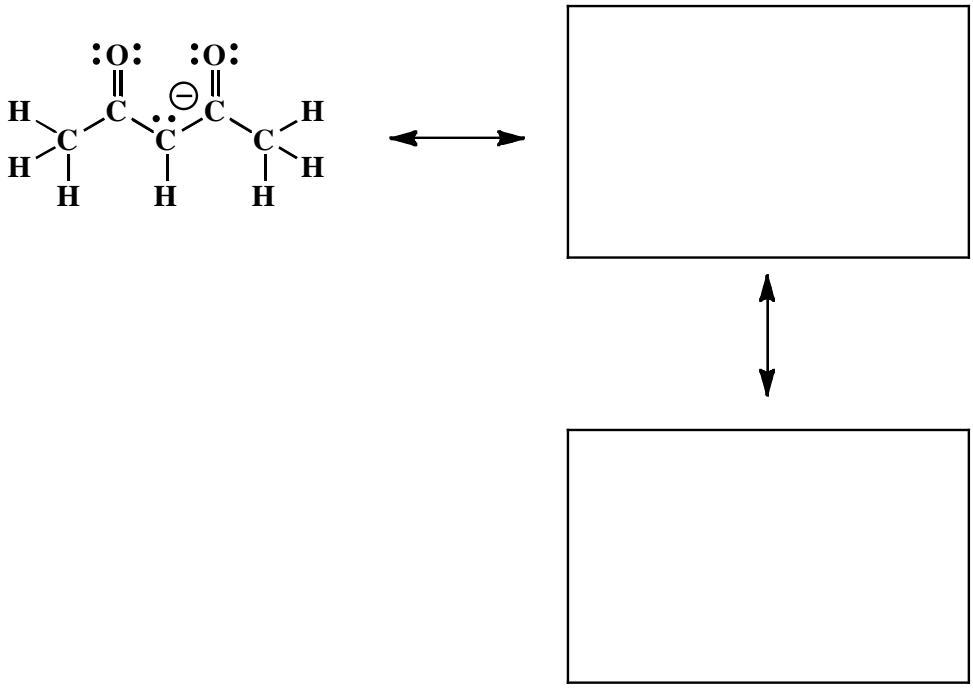

9. (1 pt each) For the following TRUE and FALSE questions, CIRCLE ALL THE TRUE STATEMENTS. This is not meant to be tricky, but please read the statements carefully so that you do not make any careless errors. We are not attempting to trick you here with complicated statements, but you still might want to take your time on these.

A. Resonance contributing structures are used when more than one structure is required to describe accurately how the electrons and charges are distributed in a molecule, generally to indicate the presence of a "pi-way".

B. Resonance contributing structures do not represent equilibrating structures, rather the hybrid (blending) of them is the true molecular representation.

C. When drawing resonance contributing structures you generally move atom nuclei and sigma bonds.

D. When drawing resonance contributing structures, you should move pi bonds (*one* bond of a double or triple bond) and lone pair electrons, not atom nuclei or sigma bonds.

E. For organic chemistry, it is best to think of electron density as particles, described by Newton's laws.

F. For organic chemistry, it is best to think of electron density as waves, described by wave equations.

G. According to the valence bond approach, the atomic orbitals on each atom are combined (hybridized) first, and bonds are derived from overlap of hybridized orbitals.

H. An sp^2 hybridized carbon atom has three hybridized orbitals, arranged in a trigonal planar geometry.

I. An sp hybridized carbon atom has two hybridized orbitals in a linear geometry.

J. An sp^3 hybridized carbon atom has four hybridized orbitals, arranged in a tetrahedral geometry.

K. A sigma bond occurs when the majority of the electron density is found on the bond axis.

L. A pi bond occurs when the majority of the electron density is found on the bond axis.

M. When comparing relative acid strengths, it is helpful to compare the relative stabilities of the conjugate base anions.

N. When comparing relative acid strength, you should put your finger in each acid to see which acid dissolves it faster.

10.

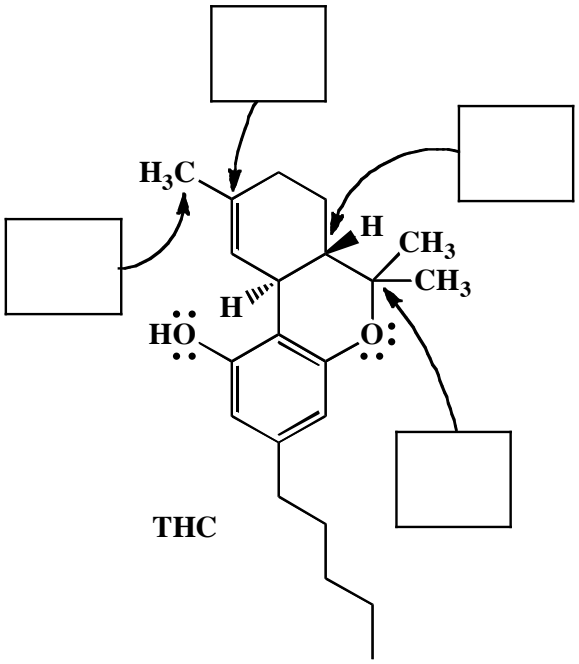

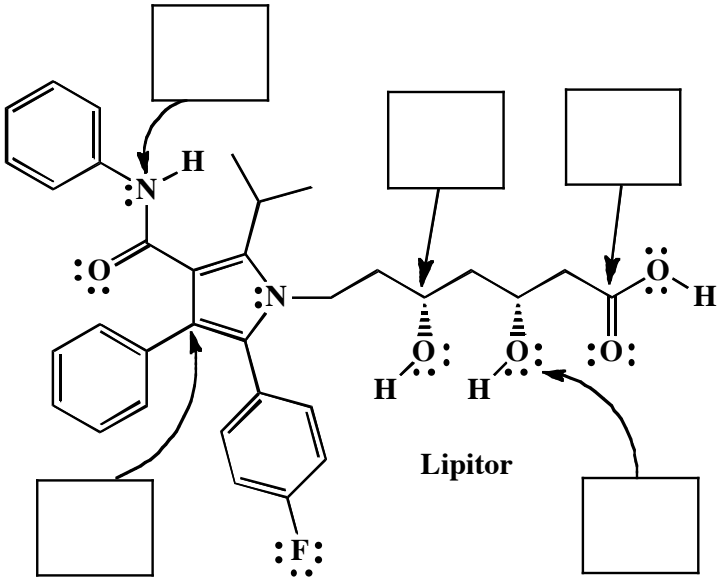

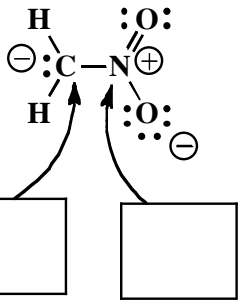

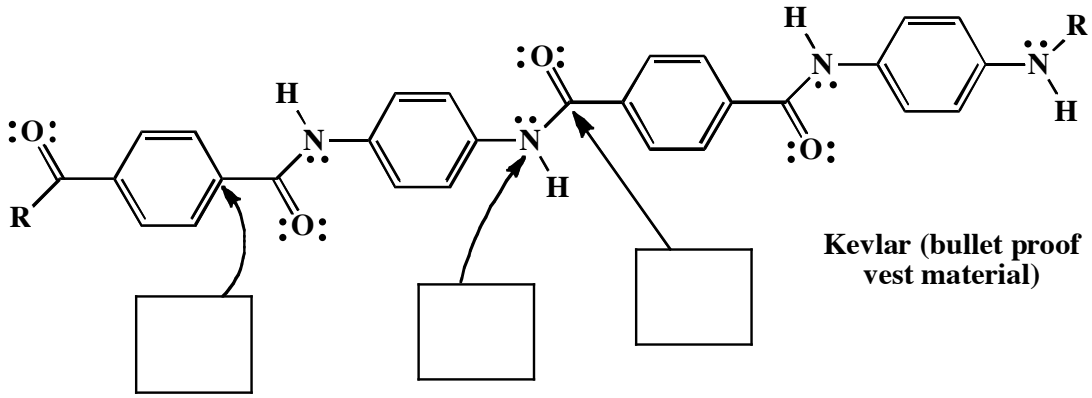

(14 pts) In the box provided, write the hybridization state (sp^3, etc.) of the atom indicated by the arrow.

11.

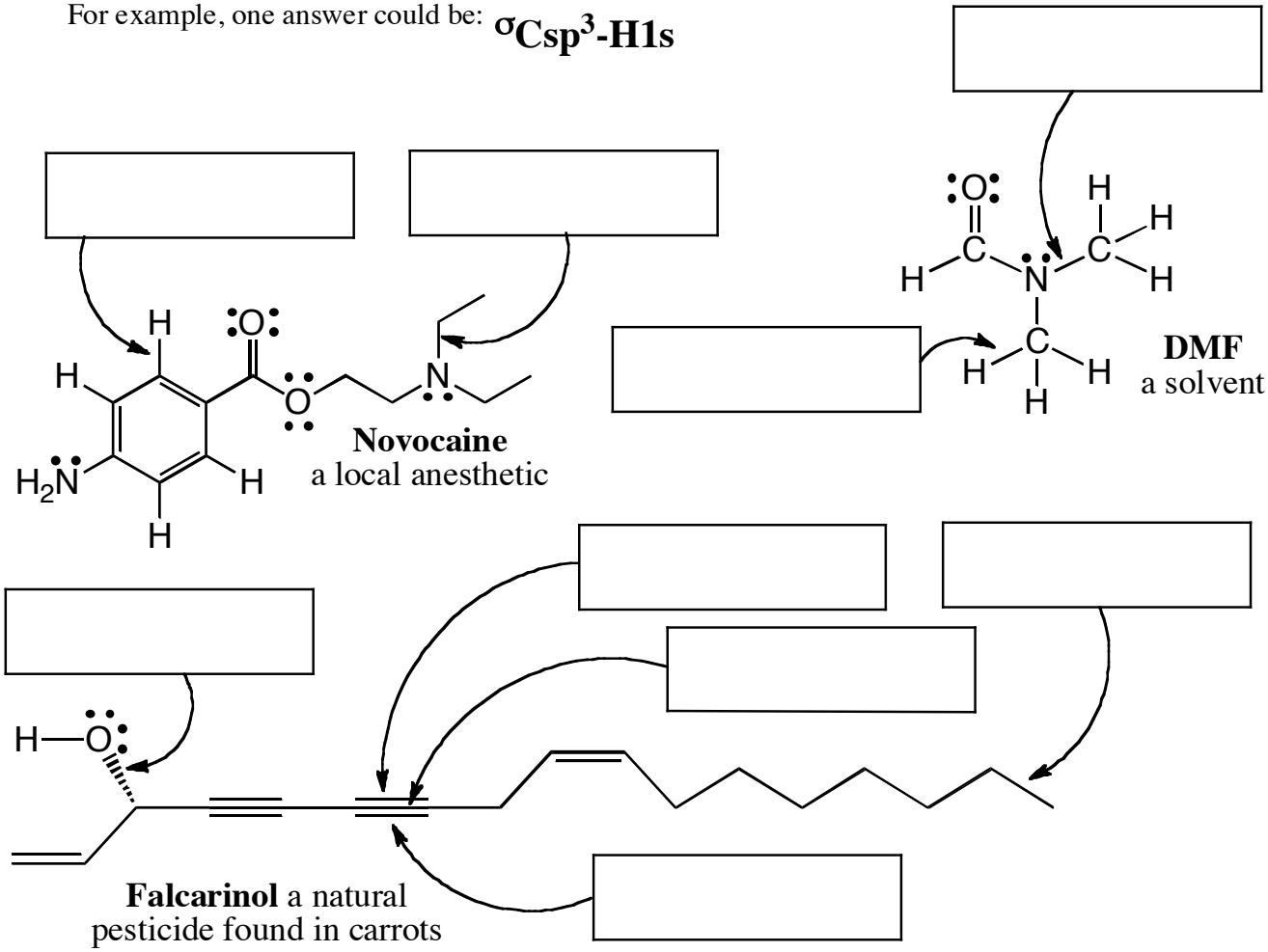

(18 pts) You knew this was going to be on the test. In the spaces provided, indicate the type of bond, and the hybridized orbitals that overlap to form the bond.
For example, one answer could be: **σCsp^3-H1s**

12.

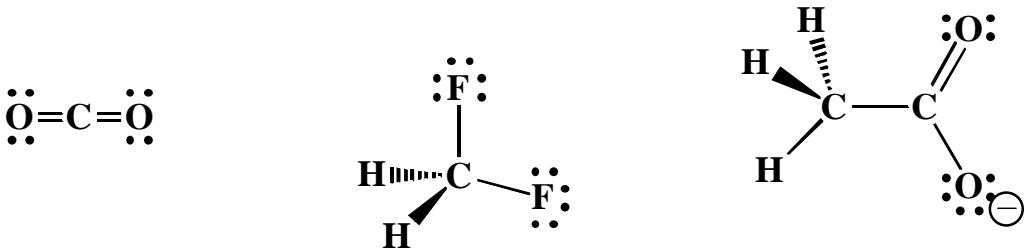

(2 pts each) For the following molecules, use the dipole moment symbol ⟶ to show the direction of the molecular dipolemoment in all molecules that have an overall molecular dipole. Note for this one you do NOT need to draw the individual bond dipole moments, just the overall molecular dipole moment,

13. (4 pts each) For each pair of molecules, circle the one that has LESS STRAIN, then put an "X" in the box under all the types of strain that explain(s) your answer:

	Angle strain	Torsional strain	Steric strain
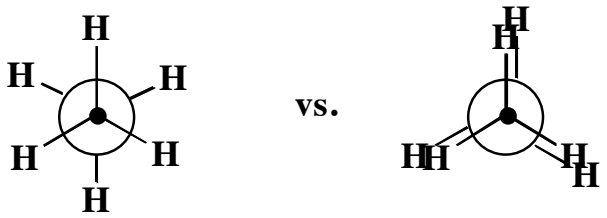	☐	☐	☐
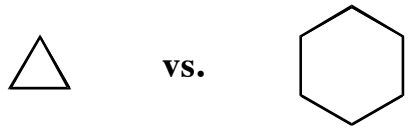	☐	☐	☐
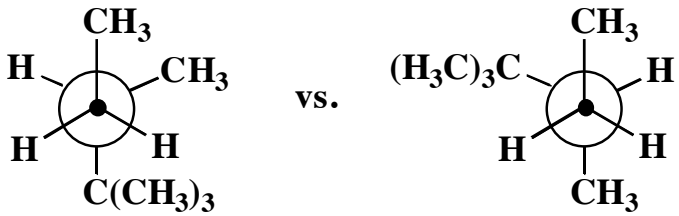	☐	☐	☐
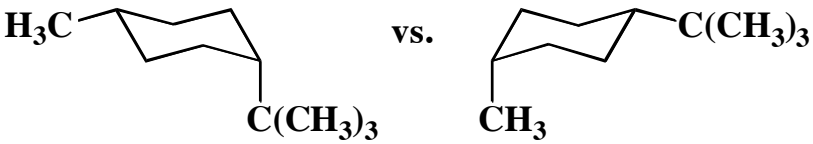	☐	☐	☐
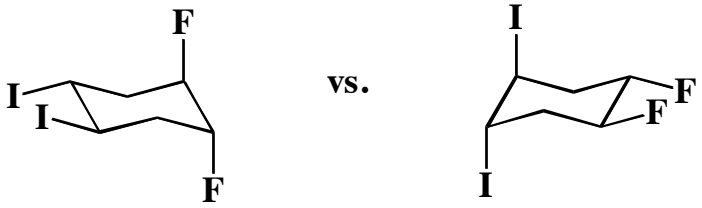	☐	☐	☐

14. (7 pts each) For the following cyclohexane derivatives, draw the two alternative chair conformations. IF there is a difference in stability, draw a circle around the more stable conformation. If there is not difference in stability, do not circle either chair form.

A)

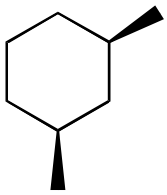

B)

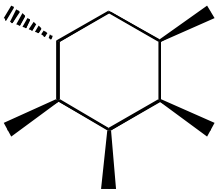

15.

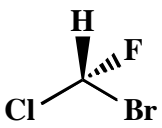

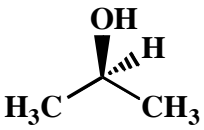

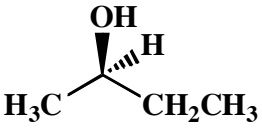

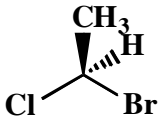

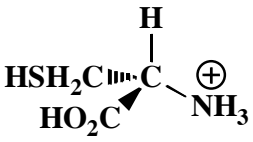

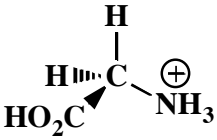

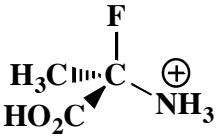

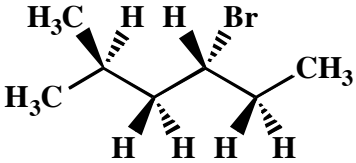

(2 pts each) Examine the following structures. For each molecule with a chiral center, assign the stereochemistry then write "R" or "S" as appropriate in the box provided below each structure. For all molecules that have no chiral centers, leave the box blank.

16.

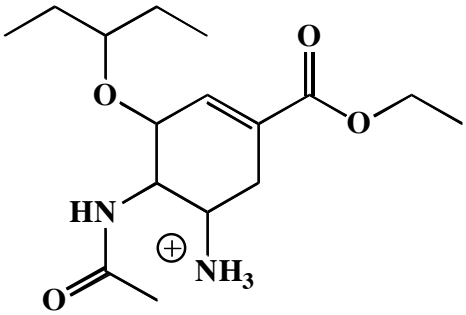

(10 pts) For the following molecules, identify all the chiral centers. Put an asterisk next to all chiral centers you find.

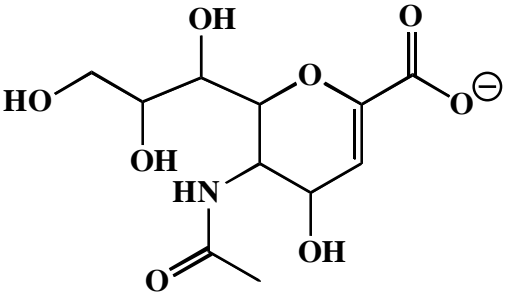

Tamiflu
(anti-flu medication)

Relenza
(anti-flu medication)

(1 pt) How many stereoisomers are possible for this molecule? _____

(1 pt) How many stereoisomers are possible for this molecule? _____

17. (29 pts) For each pair of molecules, on the line provided state whether they are (1) **enantiomers**, (2) **diastereomers**, (3) **consitutional isomers**,or (4) **same molecule.** Each pair of molecules will best be described by one of these four terms. **Next draw a circle around all the molecules that would be optically active (i.e rotate the plane of plane polarized light), and write "MESO" under any meso compounds.**

Relationship:

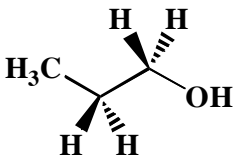
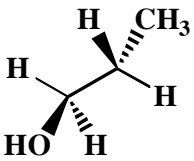

_____

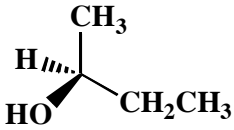
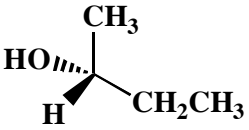

_____

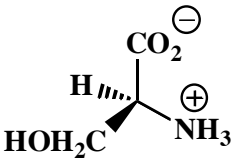
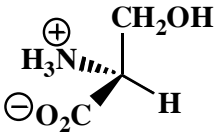

_____

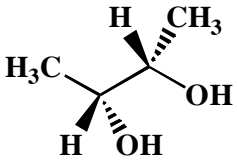
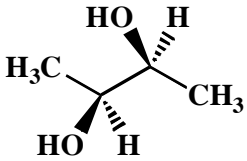

_____

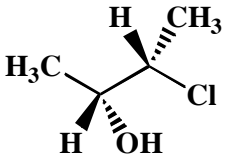
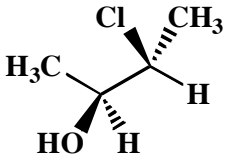

_____

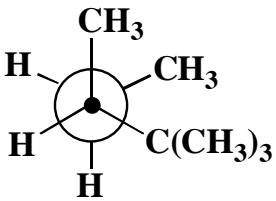
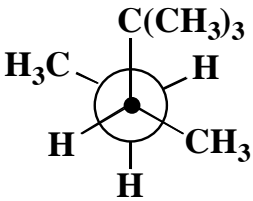

_____

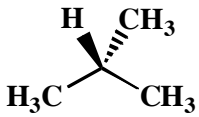
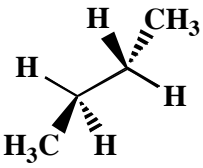

_____

18. (10 pts) For the following series of molecules, rank each with respect to the indicated parameter

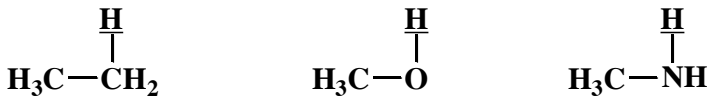

A) Relative acidity, 1 under the least acidic and 3 under the most acidic. The acidic H atom is indicated with the underline.

___ ___ ___

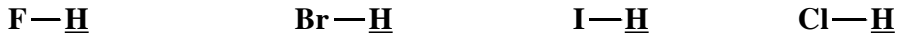

B) Relative acidity, 1 under the least acidic and 4 under the most acidic. The acidic H atom is indicated with the underline.

___ ___ ___ ___

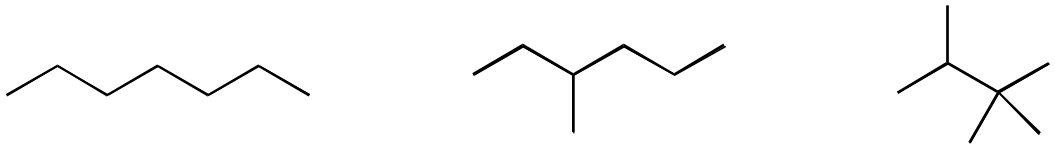

C) Relative boiling point, 1 under the lowest boiling point and 3 under the highest boiling point.

___ ___ ___

16. (5 pts each) For the following conformations, draw the Newman Projection from the perspective indicated by the eye of the observer

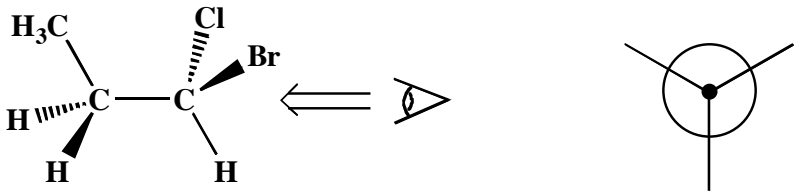

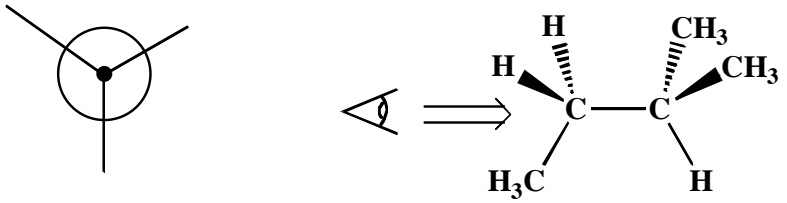

19. (20 points total) Here is an "apply what you know" problem in the format of an MCAT style passage. Circle the correct answers.

In the early 1990's Stephen Kent and coworkers, then at the Scripps Research Institute in La Jolla, California, became the first team to synthesize the pure enantiomer of a natural protein. They synthesized the enantiomer of a protein called the AIDS protease, a 99 amino acid protein that is encoded by the HIV-1 virus. The AIDS protease is an enzyme, meaning it is a protein that carries out a chemical reaction. The reaction carried out by the AIDS protease is cleavage of other proteins, a process that involves breaking amide bonds. The reaction caused by the AIDS protease helps to cause the fatal symptoms of HIV-1, so stopping the action of the AIDS protease with drugs is an important way in which HIV-1 infection is managed.

The Kent team synthesized the enantiomer of the AIDS protease by starting with the enantiomers of the natural L-amino acids. Within the 99 amino acids there are a total of 106 chiral centers. One of the ways in which Kent and his team proved they had succeeded in making the first enantiomer of a natural protein is that their enzyme reacted with the enantiomer of the substrate molecule known to react with the natural version of the AIDS protease.

1. (4 pts) The common amino acids are referred to as being "L" amino acids. The "L" designation means:

A. They rotate plane polarized light in the" L" or "+" direction
B. They rotate plane polarized light in the "L" or "-" direction
C. They all possess a chiral center that is structurally related to the chiral center in L-glyceraldehyde
D. They are Less filling

2. (4 pts) What is the maximum number of stereoisomers possible for a molecule with the same number of chiral centers as the AIDS protease?

A. 1
B. 2^{99}
C. 10^{99}
D. 2^{106}

3. (4 pts) If a solution of the natural AIDS protease rotates the plane of plane polarized – 25°, the Kent enantiomer at the same concentration will rotate the plane of plane polarized light:

A. +25°
B. –25°
C. –50°
D. No rotation will be observed

19. (cont.)

4. (8 pts) The following structures are the three L amino acids L-alanine, L-serine and L-threonine:

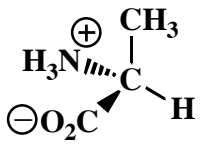

L-alanine

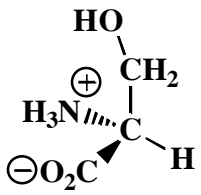

L-serine

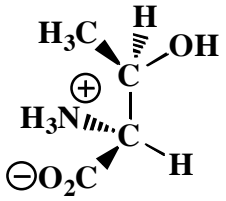

L-threonine

Draw a circle around the correct group (A., B., or C.) of these amino acids that Kent and his team had to use to produce the actual enantiomer of the natural AIDS protease:

Group A

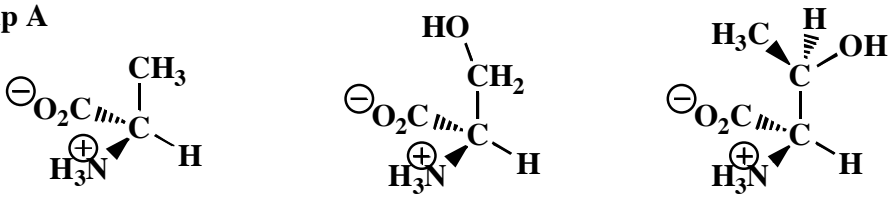

Group B

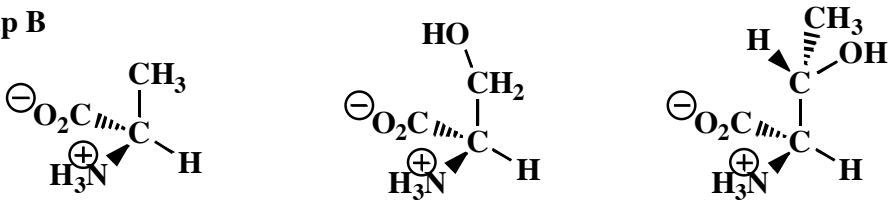

Group C

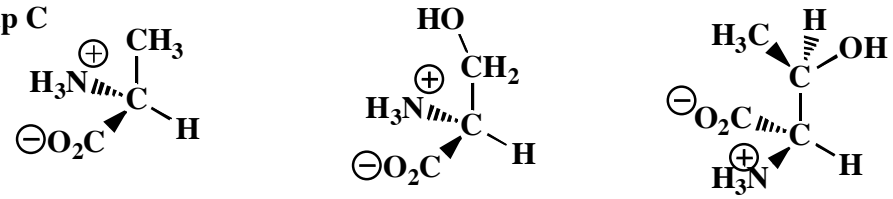

NOTICE THIS!!

In no more than two sentences, explain why your answer is the correct one and why the other two are wrong.