KEY

Write the predominant product or products that will occur for each transformation. **If a new chiral center is created and a racemic mixture is formed, you must draw both enantiomers and write "racemic" under the structure. Use wedges and dashes to indicate stereochemistry. To get full credit, you only need to write the major organic product for these. You do not have to worry about the other products.**

A)

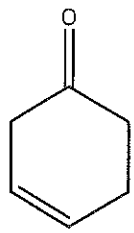

1) 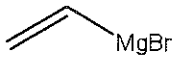

2) HCl/H_2O (mild acid)

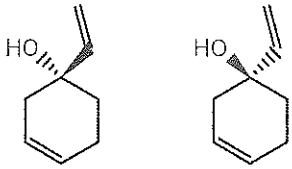

racemic

B)

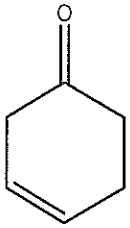

1) 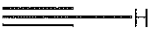

2) HCl/H_2O (mild acid)

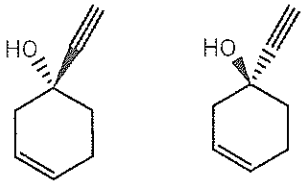

racemic

C)

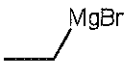

1) 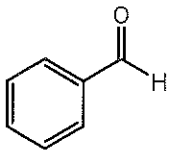

2) ~~$NaHCO_3/H_2O$~~ (mild acid)

HCl / H2O

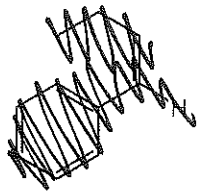

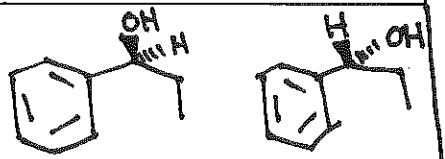

racemic

D)

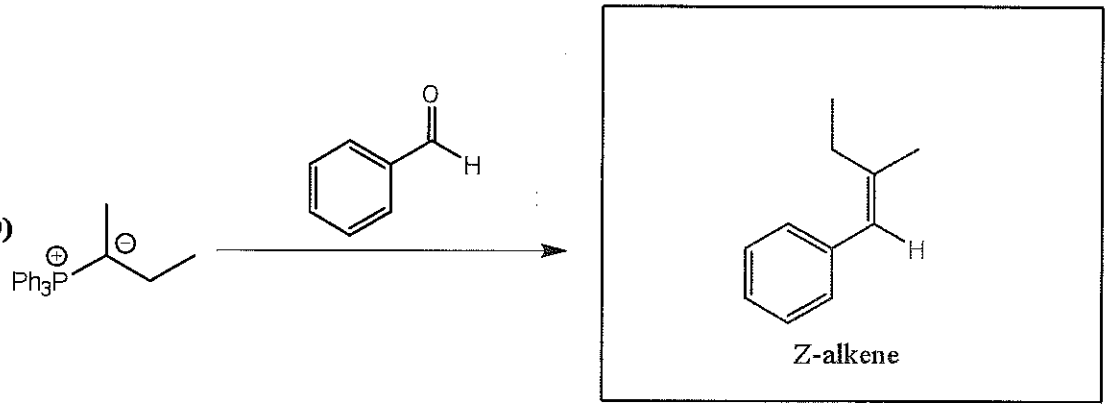
Ph3P
O
H
H
Z-alkene

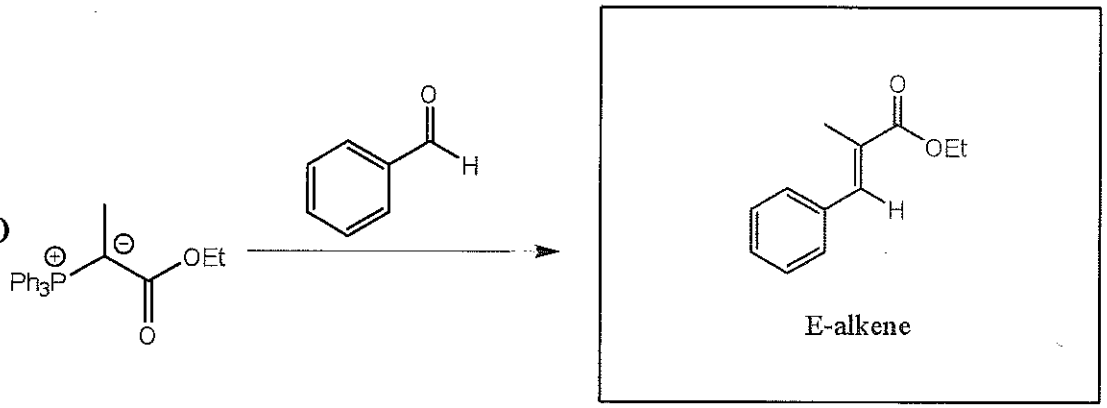

E)

Ph3P
OEt
O
O
H
O
OEt
H
E-alkene

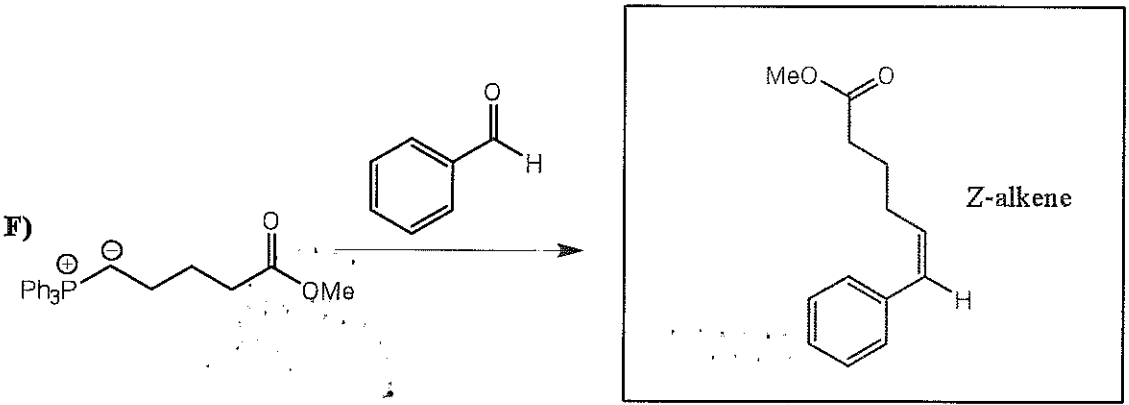

F)

Ph3P
O
OMe
O
H
MeO
O
Z-alkene
H

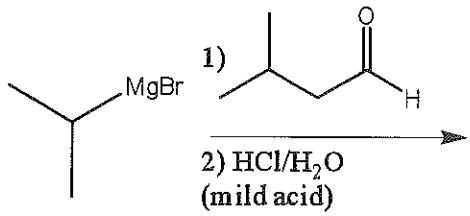

G)

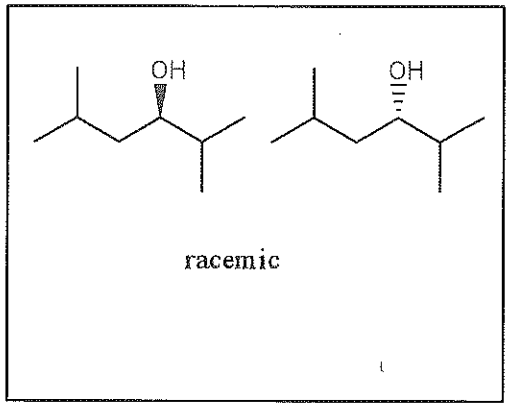

MgBr
1)
O
H
2) HCl/H2O
(mild acid)

OH
OH
racemic

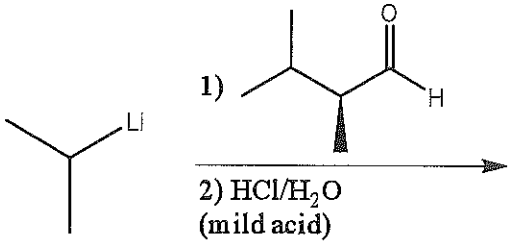

H)

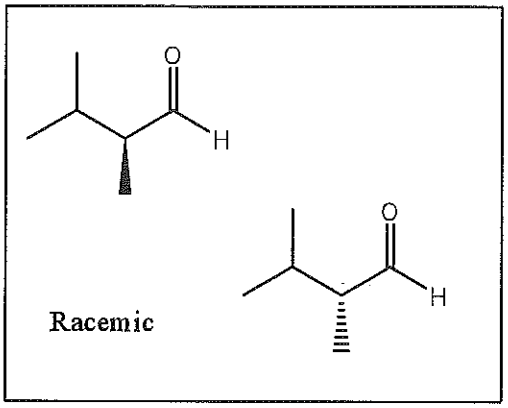

Li
1)
O
H
2) HCl/H2O
(mild acid)

O
H
O
H
Racemic

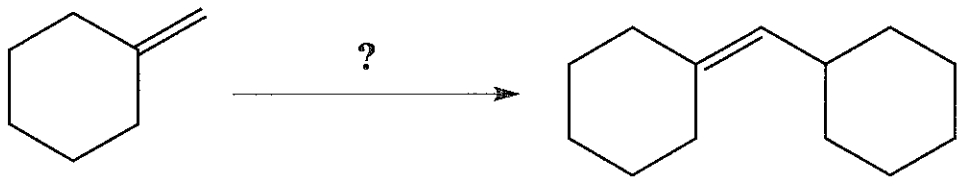

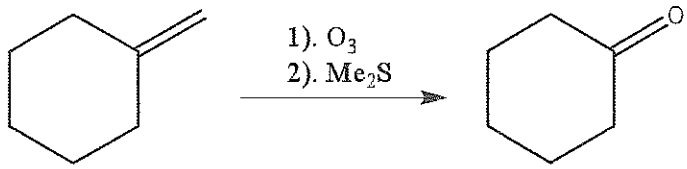

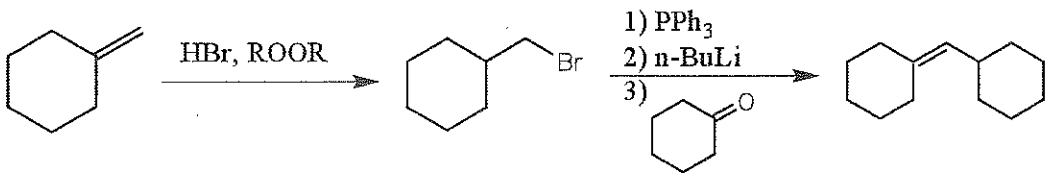

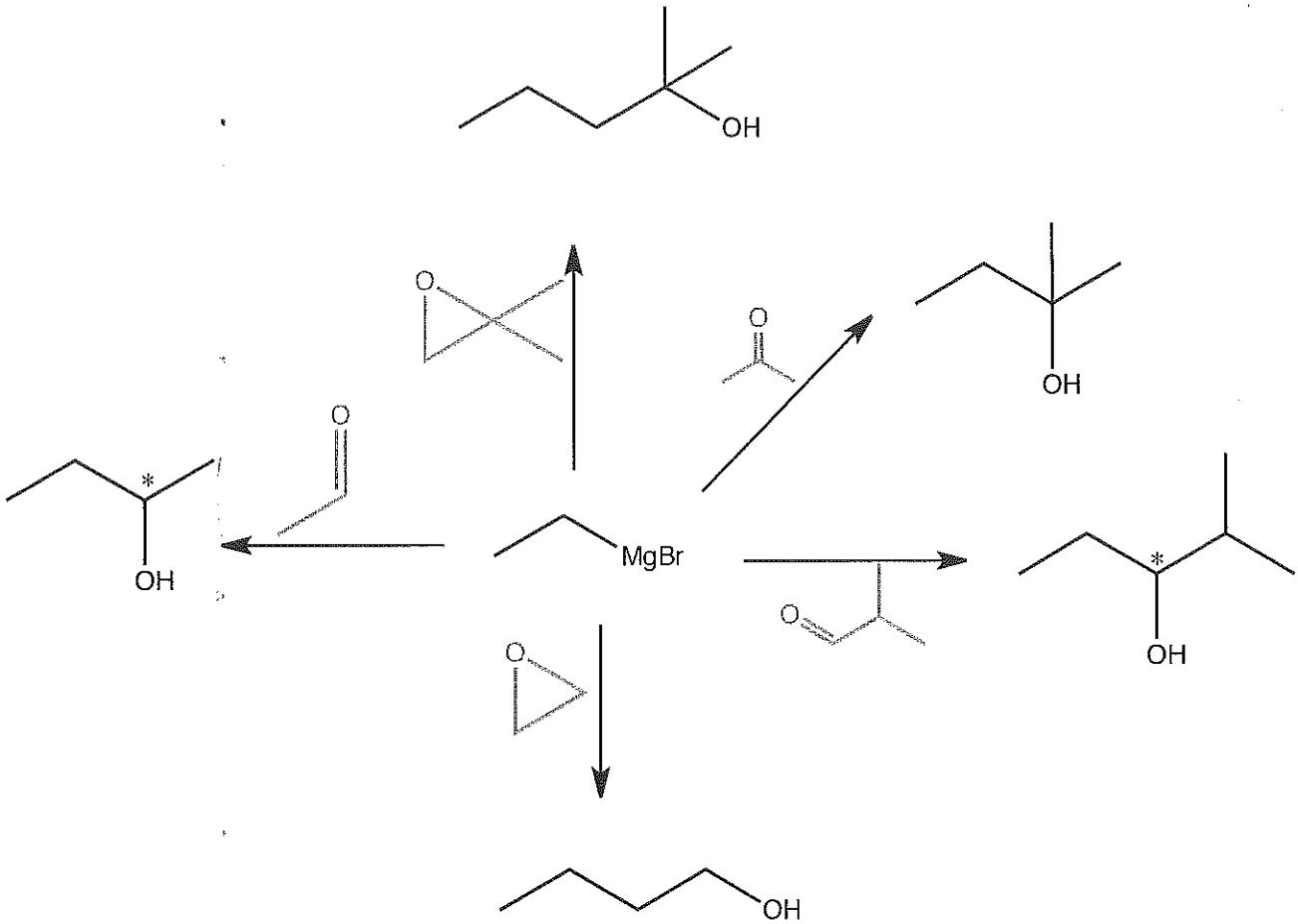

These are synthesis questions. You need to show how the starting material can be converted into the product(s) shown. You may use any reactions we have learned. Show all the reagents you need. Show each molecule synthesized along the way and be sure to pay attention to the regiochemsitry. If a racemic mixture is made, draw both enantiomers using wedges and dashes and make sure to write "racemeic".

All of the carbon atoms of the products must come from the starting materials for this one!

OH
O
O
OH
O
*
OH
MgBr
O
*
OH
O
OH

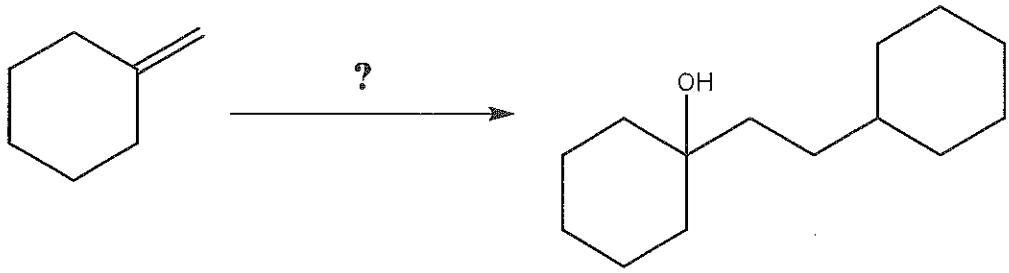

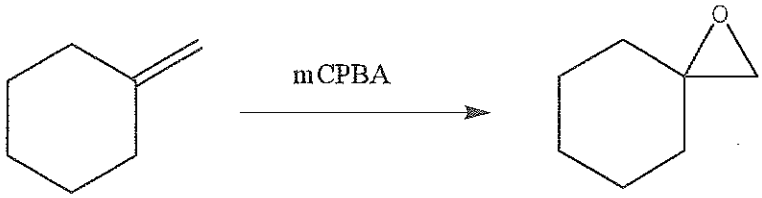

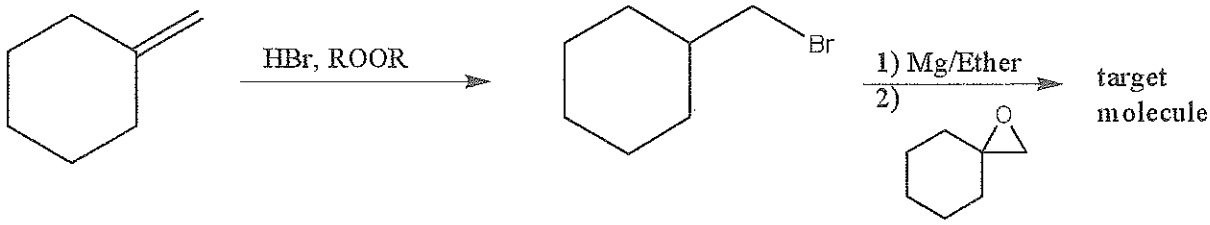

These are synthesis questions. You need to show how the starting material can be converted into the product(s) shown. You may use any reactions we have learned. Show all the reagents you need. Show each molecule synthesized along the way and be sure to pay attention to the regiochemsitry. If a racemic mixture is made, draw both enantiomers using wedges and dashes and make sure to write "racemeic".

All of the carbon atoms of the products must come from the starting materials for this one!

1.

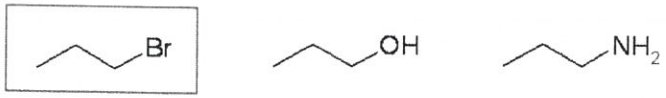
Br
OH
NH2

2.

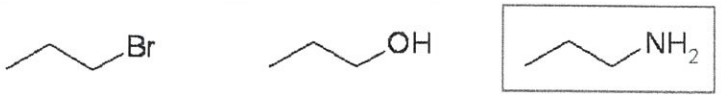
Br
OH
NH2

3.

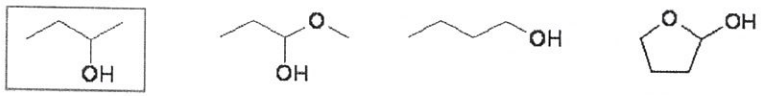
OH
O
OH
OH
O
OH

4.

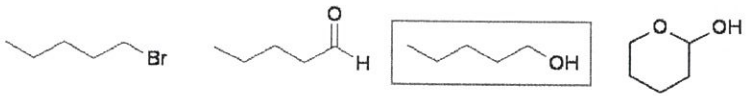
Br
O
H
OH
O
OH

5.

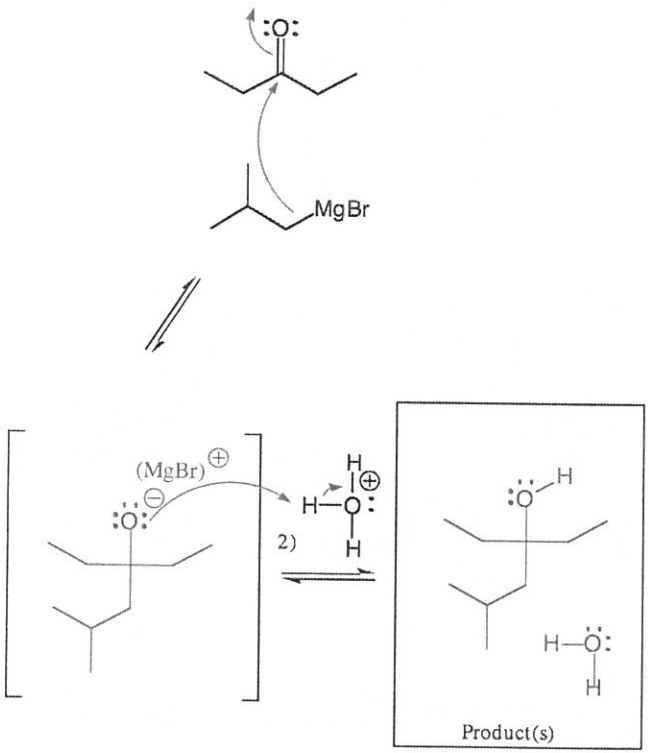
:O:
MgBr
(MgBr)⊕
:O:⊖
H
H—O:
H
2)
:O—H
H—O:
H
Product(s)

6.

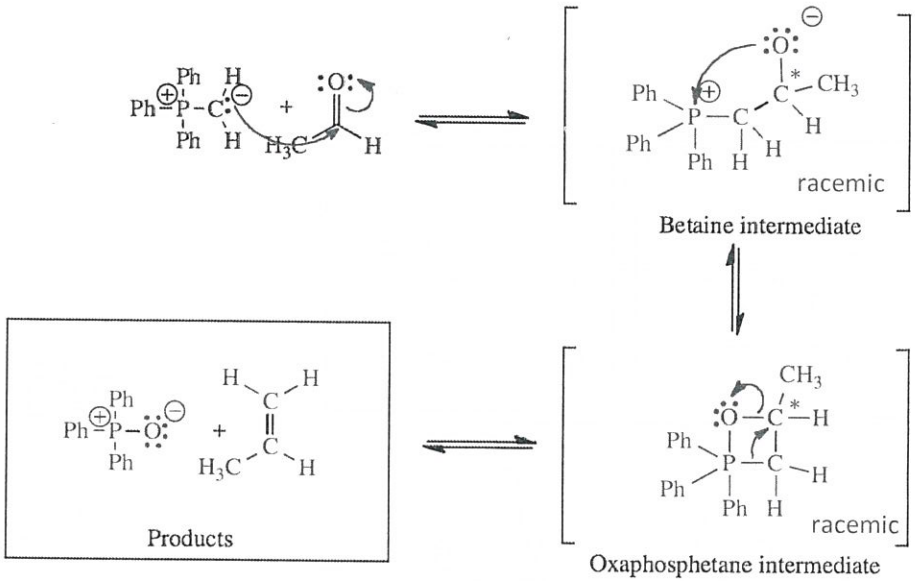
Ph
Ph
P
C
Ph
H
H
:O:
H3C
H
:O:
CH3
C
H
Ph
P
C
Ph
H
H
racemic
Betaine intermediate
Ph
P
O
Ph
H
C
C
H3C
H
H
Products
CH3
:O
C
H
Ph
P
C
Ph
Ph
H
H
racemic
Oxaphosphetane intermediate

7.

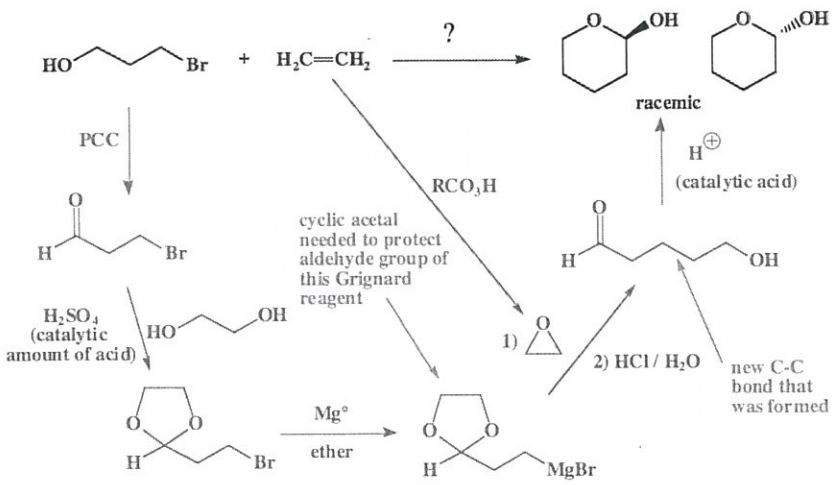
HO
Br
+
H2C=CH2
?
racemic
PCC
RCO3H
H⊕
(catalytic acid)
cyclic acetal needed to protect aldehyde group of this Grignard reagent
H2SO4 (catalytic amount of acid)
1)
2) HCl / H2O
new C-C bond that was formed
Mg°
ether
MgBr

8.

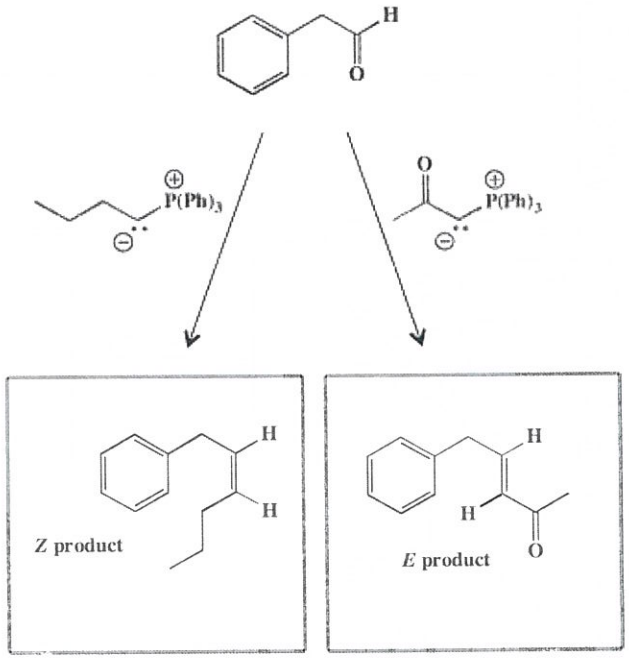
P(Ph)3
Z product
E product

9.

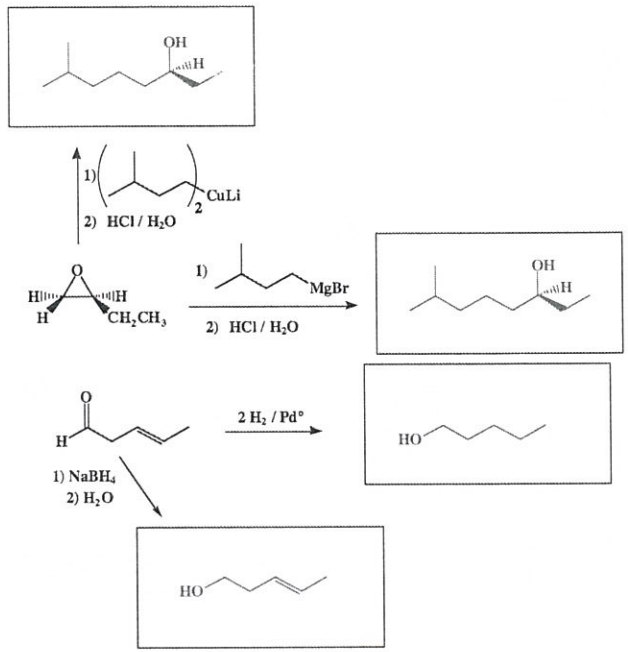
1)
CuLi
2) HCl / H2O
CH2CH3
MgBr
2 H2 / Pd°
1) NaBH4
2) H2O
HO

10.

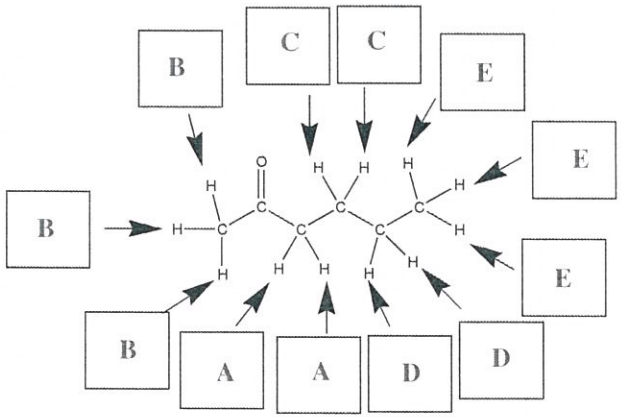
B
C
C
E
E
B
E
B
A
A
D
D

11.

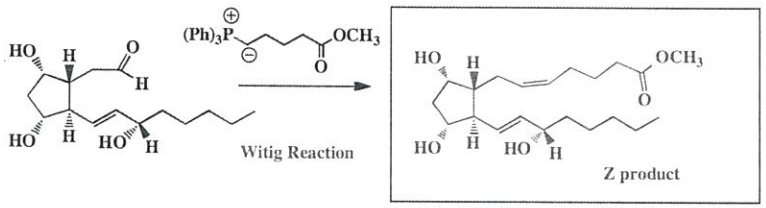
Witig Reaction
Z product

12.

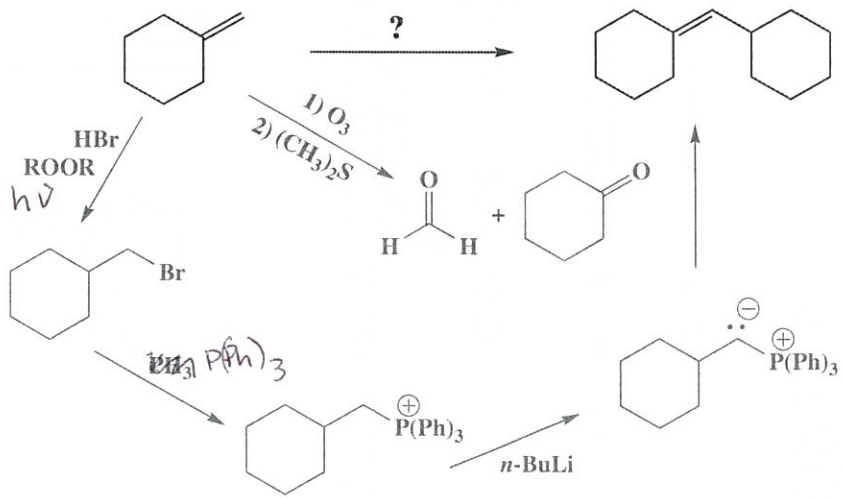
?
1) O_3
2) $(CH_3)_2S$
HBr
ROOR
hν
Br
$P(Ph)_3$
$P(Ph)_3$
n-BuLi
$P(Ph)_3$