Chemistry 320N
Dr. Brent Iverson
Practice Homework
February 27, 2025

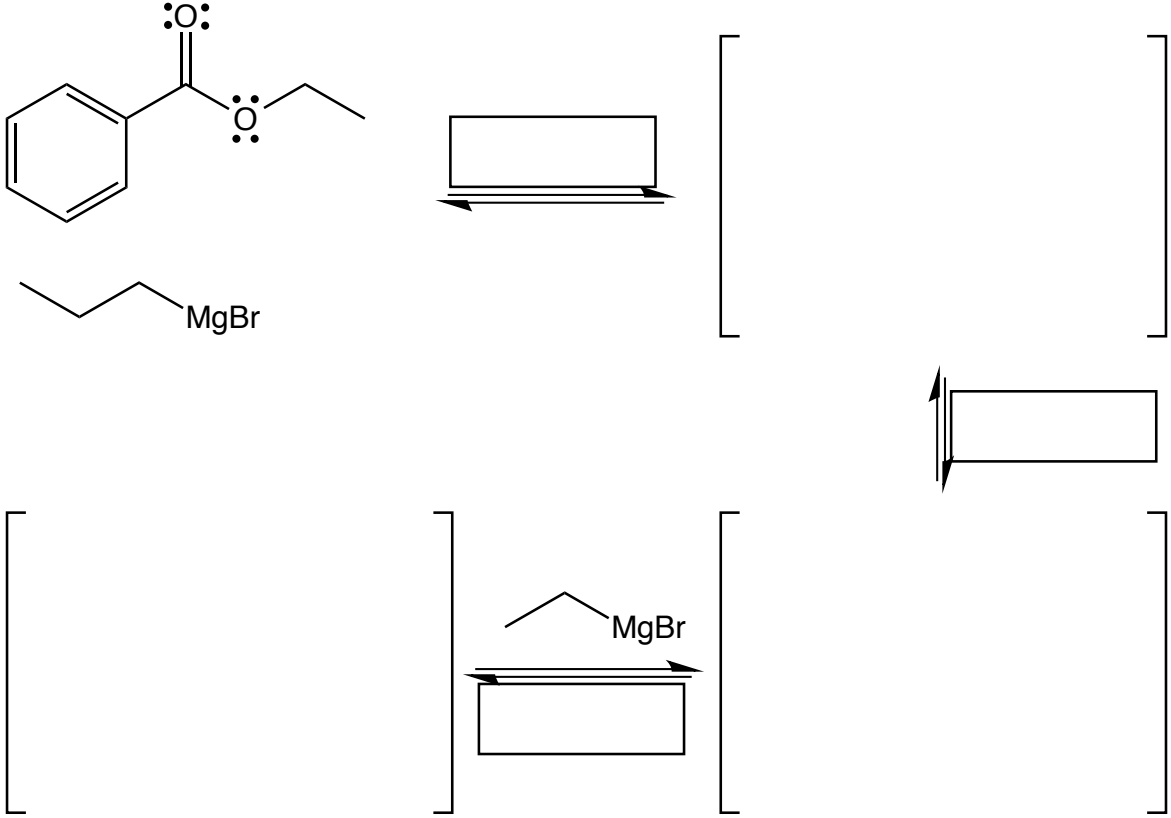

Complete the mechanism for the following reaction. **Be sure to show arrows to indicate movement of <u>all</u> electrons, write <u>all</u> lone pairs, <u>all</u> formal charges, and <u>all</u> the products for each step.** Remember, I said <u>all</u> the products for each step. **IF A NEW CHIRAL CENTER IS CREATED IN AN INTERMEDIATE OR PRODUCT, MARK IT WITH AN ASTERISK AS RACEMIC IF RELEVANT. In the box provided adjacent to each arrow, write the kind of mechanistic element you used ("make a bond","add a proton" etc.).**

Grignard Reacting with Esters

Chemist Opens Flask

2)

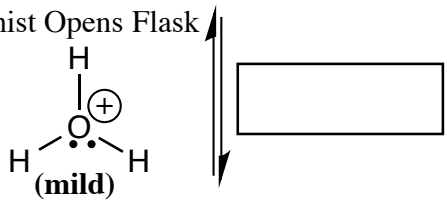

Products

This is an example of Mechanism____

followed by Mechanism____

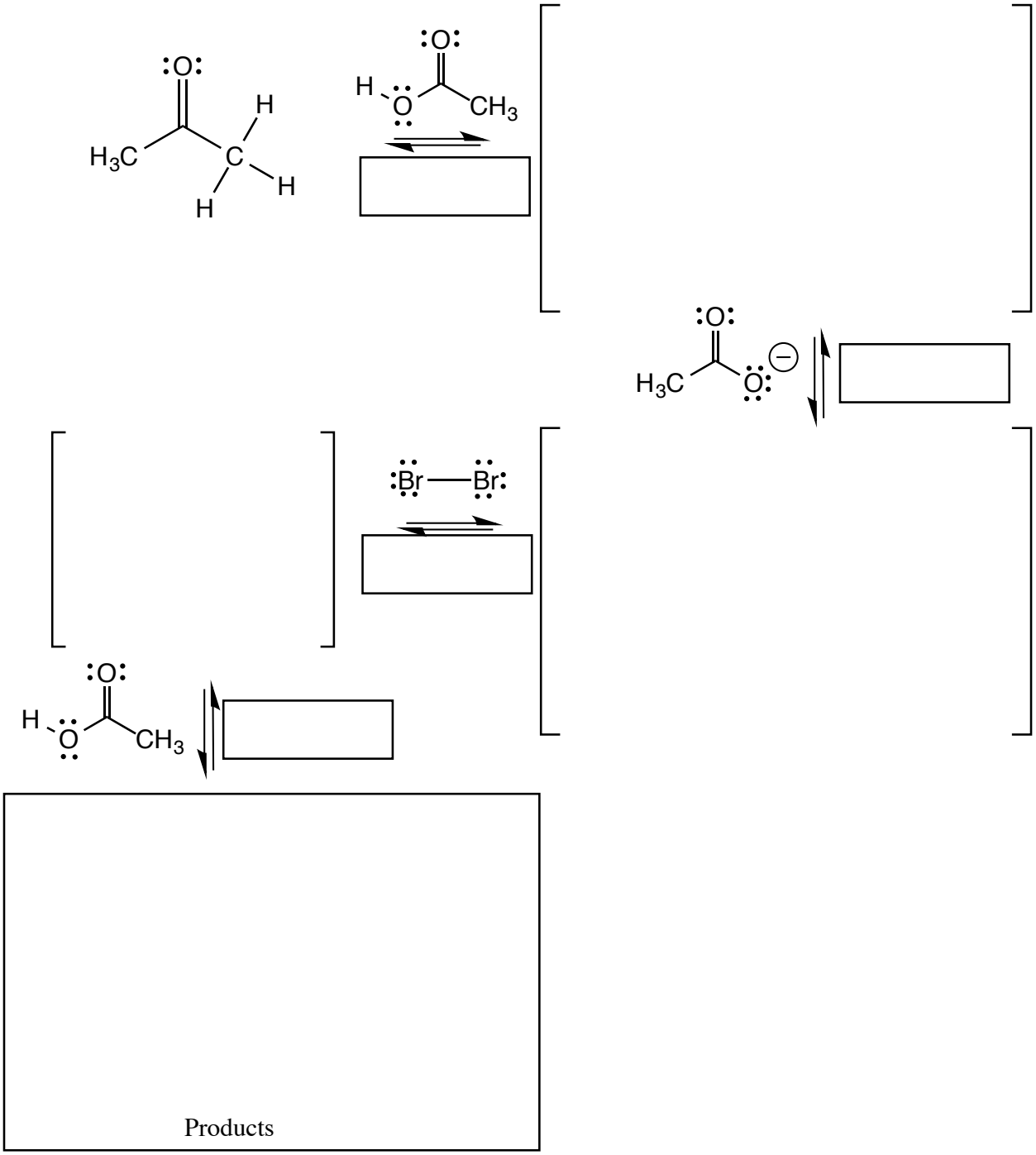

Complete the mechanism for the following reaction. **Be sure to show arrows to indicate movement of <u>all</u> electrons, write <u>all</u> lone pairs, <u>all</u> formal charges, and <u>all</u> the products for each step.** Remember, I said <u>all</u> the products for each step. **IF A NEW CHIRAL CENTER IS CREATED IN AN INTERMEDIATE OR PRODUCT, MARK IT WITH AN ASTERISK AS RACEMIC IF RELEVANT. In the box provided adjacent to each arrow, write the kind of mechanistic element you used ("make a bond", "add a proton" etc.).**

α-Halogenation of an Aldehyde or Ketone Catalyzed by Acid

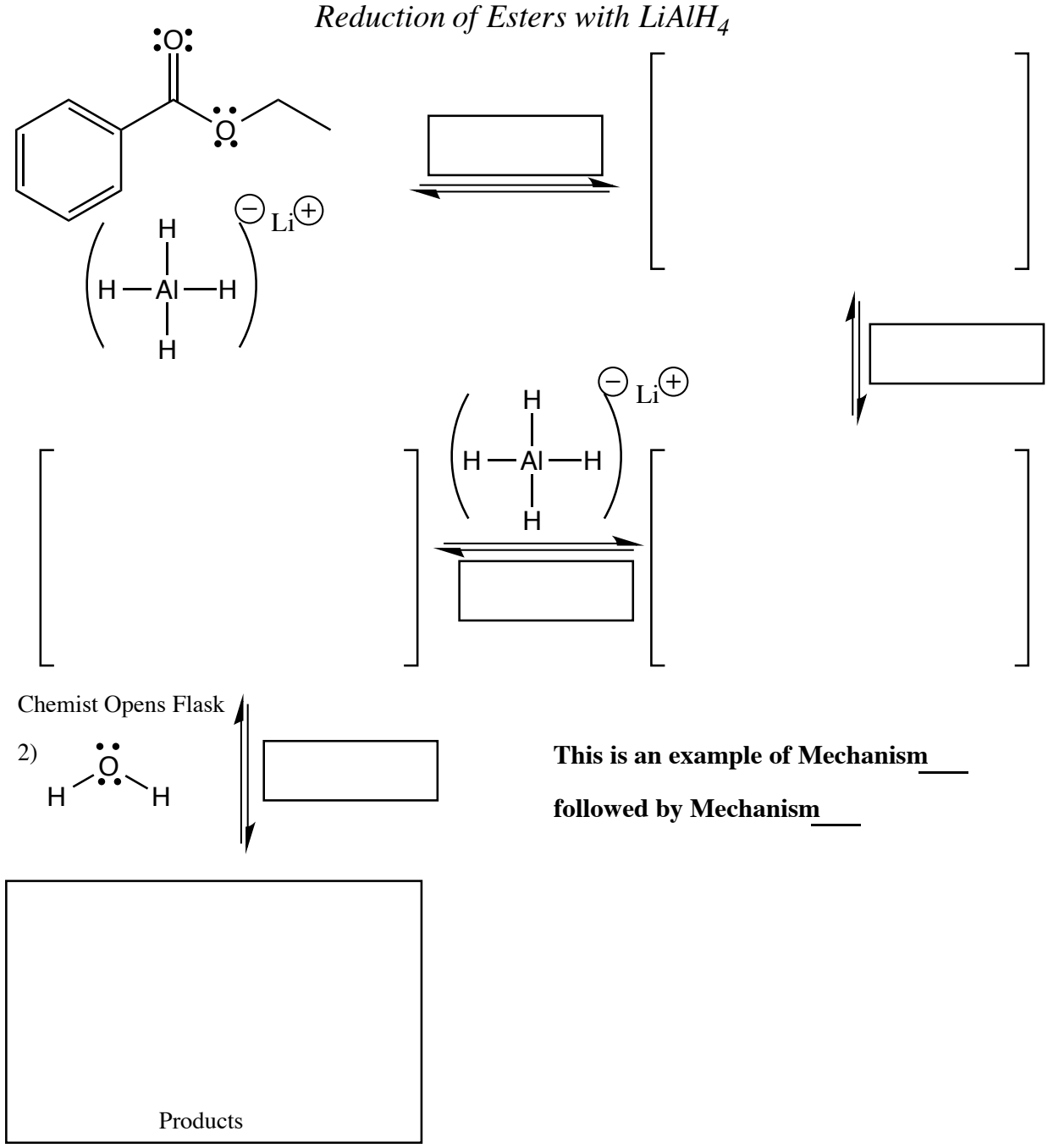

Complete the mechanism for the following reaction. **Be sure to show arrows to indicate movement of <u>all</u> electrons, write <u>all</u> lone pairs, <u>all</u> formal charges, and <u>all</u> the products for each step.** Remember, I said <u>all</u> the products for each step. **IF A NEW CHIRAL CENTER IS CREATED IN AN INTERMEDIATE OR PRODUCT, MARK IT WITH AN ASTERISK AS RACEMIC IF RELEVANT. In the box provided adjacent to each arrow, write the kind of mechanistic element you used ("make a bond","add a proton" etc.).**

Reduction of Esters with $LiAlH_4$

This is an example of Mechanism___

followed by Mechanism___

Signature_____ Pg 5 _____ (35)

12.

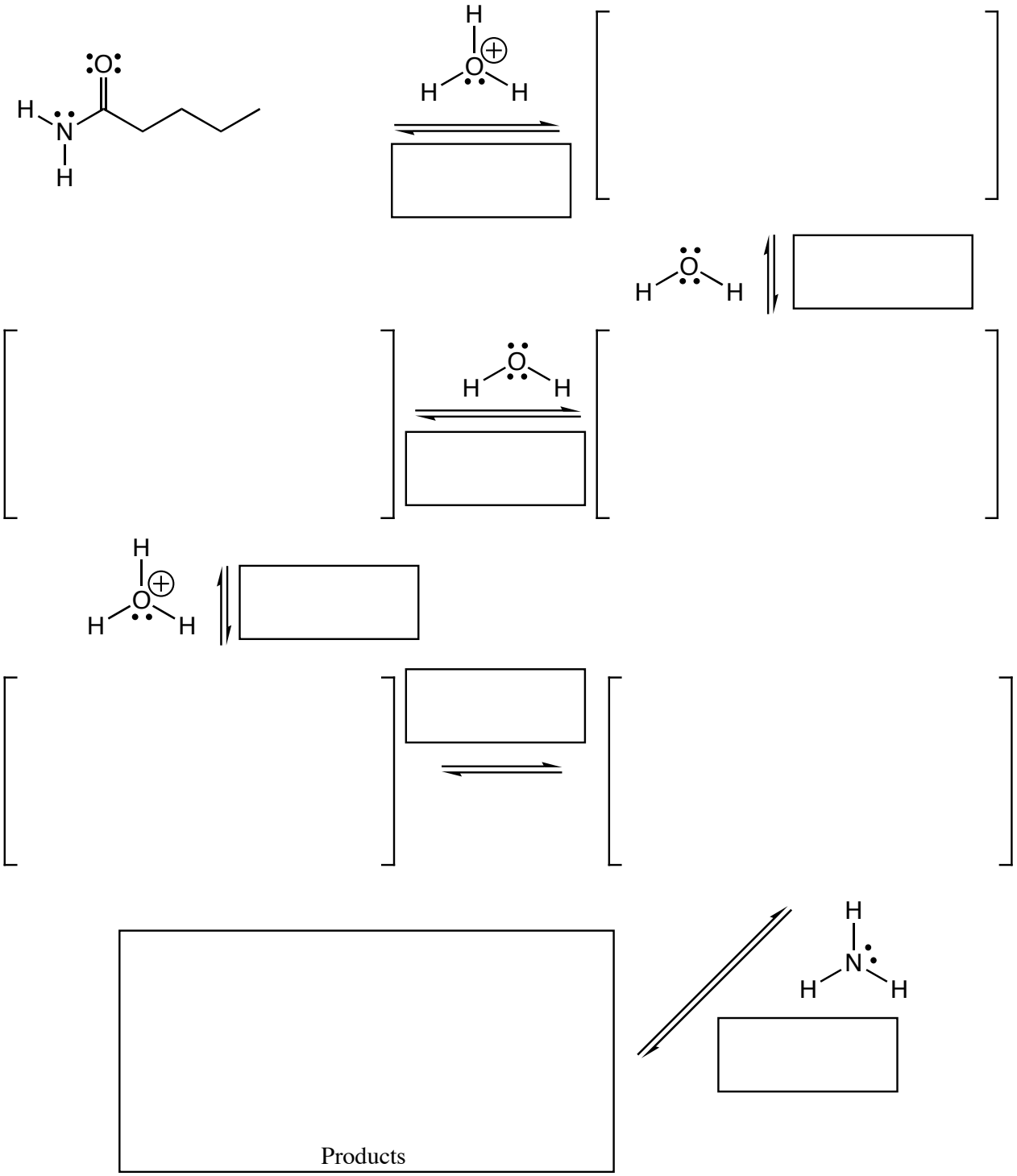

(35 pts) Complete the mechanism for the following amide hydrolysis reaction. **Be sure to show arrows to indicate movement of <u>all</u> electrons, write <u>all</u> lone pairs, <u>all</u> formal charges, and <u>all</u> the products for each step.** Remember, I said <u>all</u> the products for each step. **IF A NEW CHIRAL CENTER IS CREATED IN AN INTERMEDIATE OR PRODUCT, MARK IT WITH AN ASTERISK AND LABEL IT AS RACEMIC IF APPROPRIATE. In the boxes provided, write which of the 4 mechanistic elements describes each step (make a bond, break a bond, etc.).**

Signature_____ Pg 6 _____ (30)

13.

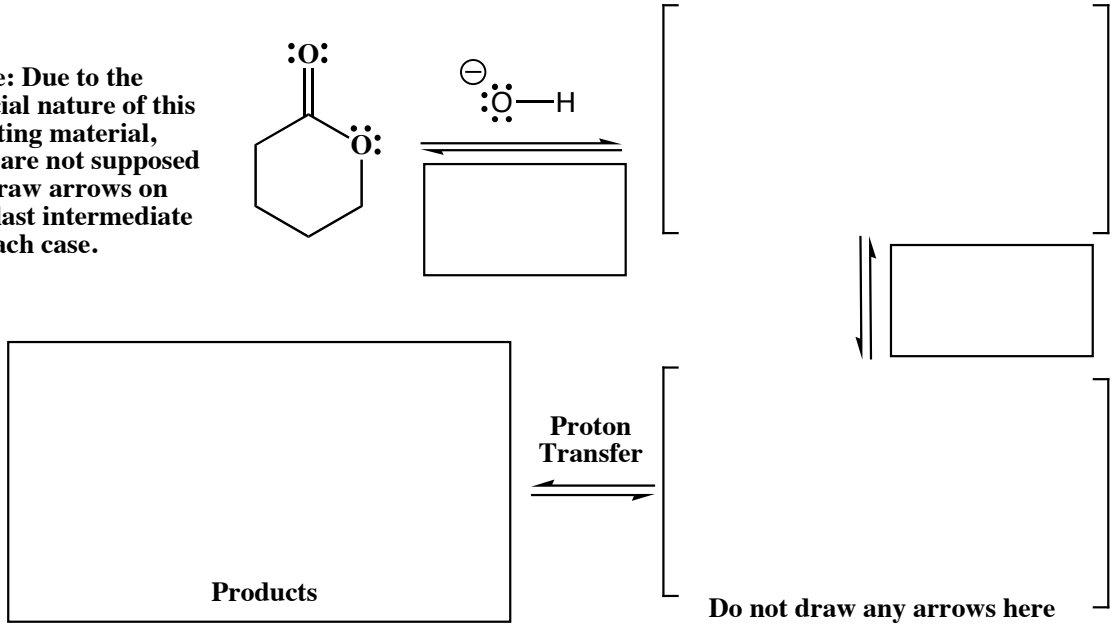

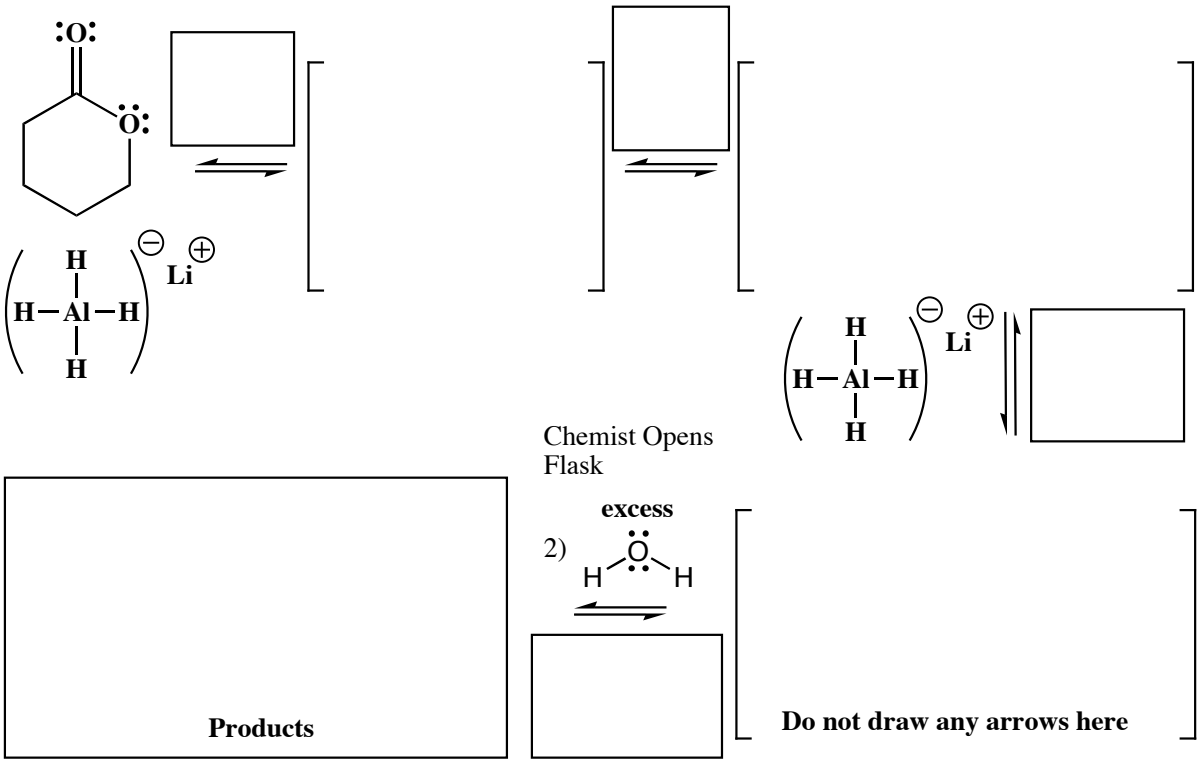

(30 pts) Complete the mechanisms for the following two lactone reactions. **Be sure to show arrows to indicate movement of <u>all</u> electrons, write <u>all</u> lone pairs, <u>all</u> formal charges, and <u>all</u> the products for each step.** Remember, I said <u>all</u> the products for each step. **IF A NEW CHIRAL CENTER IS CREATED IN AN INTERMEDIATE OR PRODUCT, MARK IT WITH AN ASTERISK AND LABEL IT AS RACEMIC IF APPROPRIATE. In the boxes provided, write which of the 4 mechanistic elements describes each step (make a bond, break a bond, etc.).**

Note: Due to the special nature of this starting material, you are not supposed to draw arrows on the last intermediate in each case.

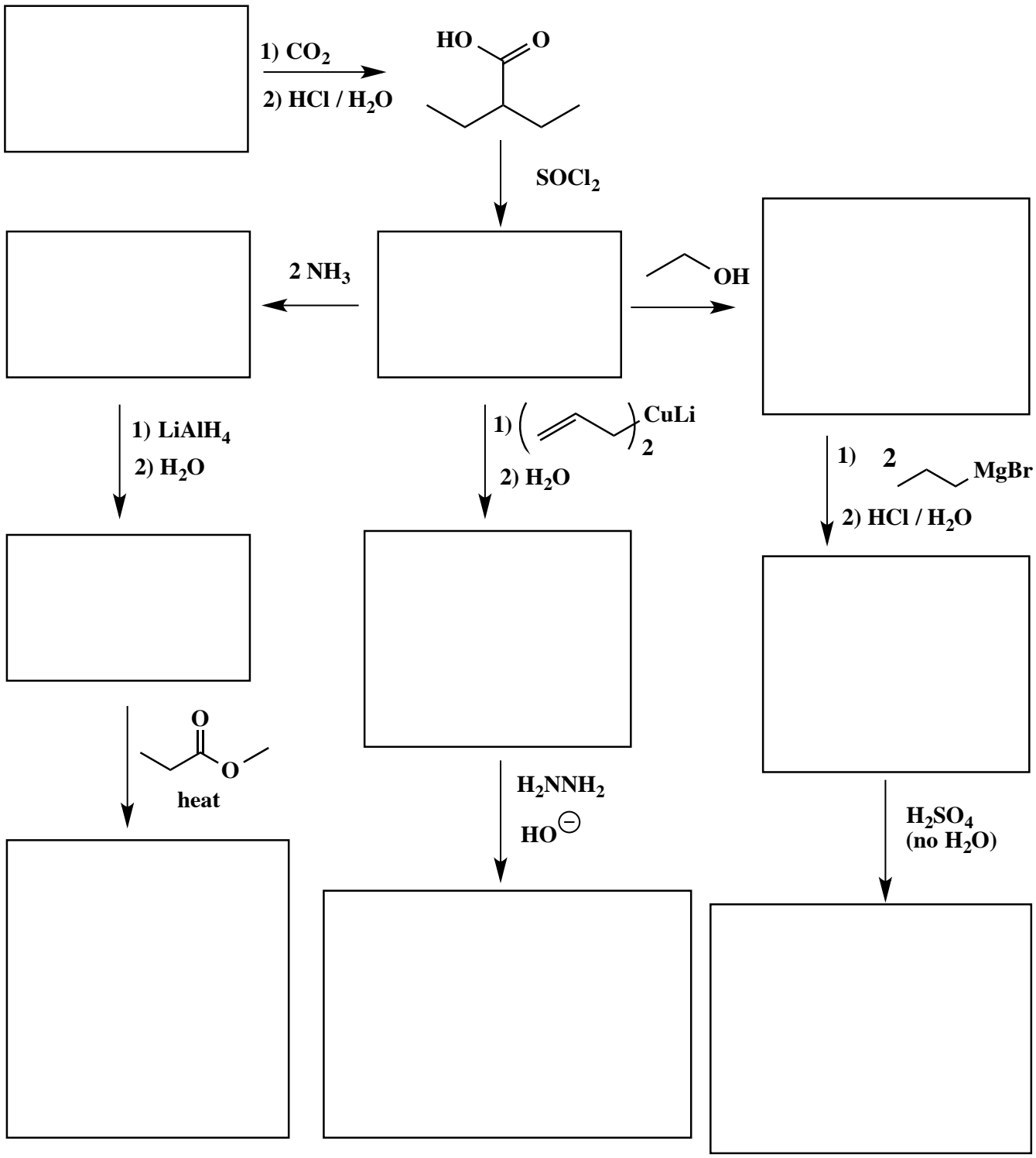

Fill in the box with the product or products that are missing from the following chemical reaction equations. When a racemic mixture is formed, **you must write "racemic" under both structures EVEN THOUGH YOU DREW BOTH STRUCTURES**.

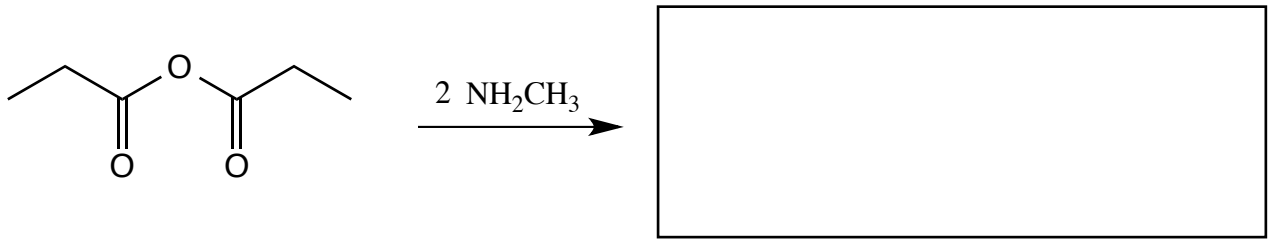

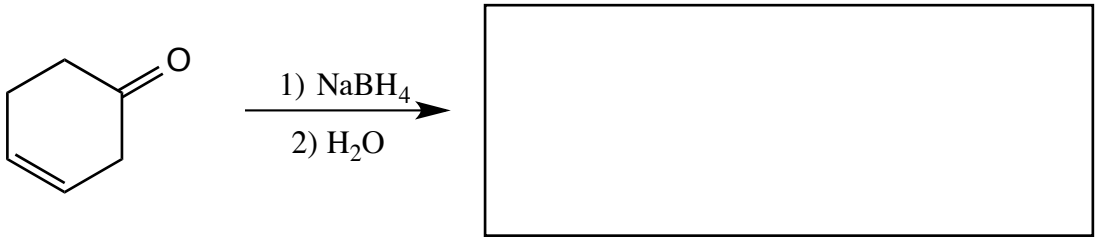

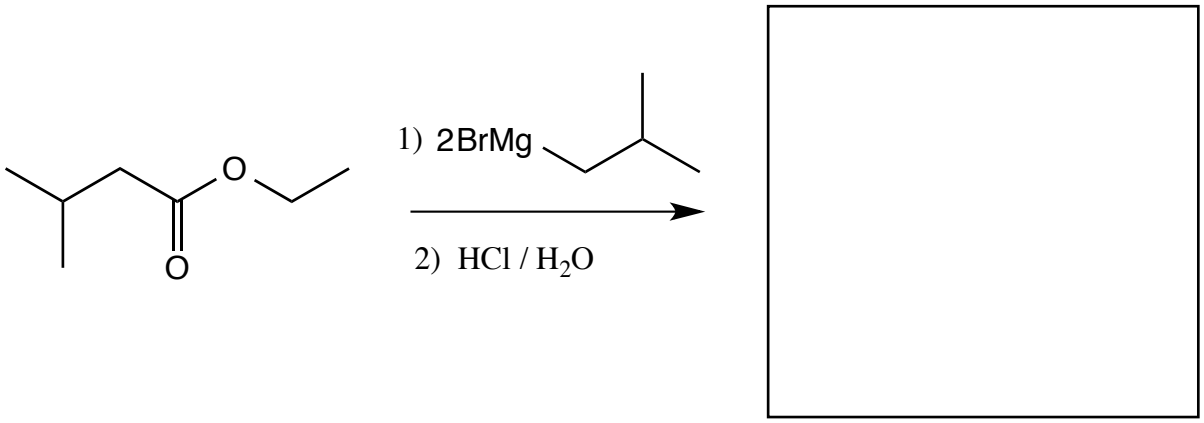

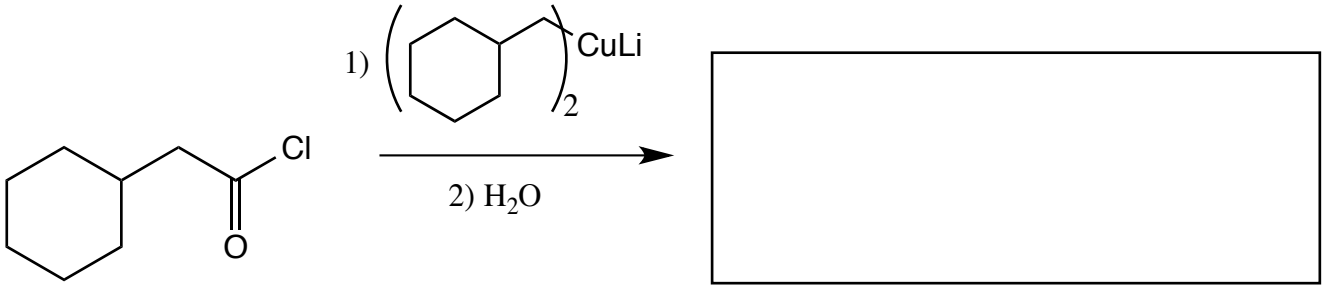

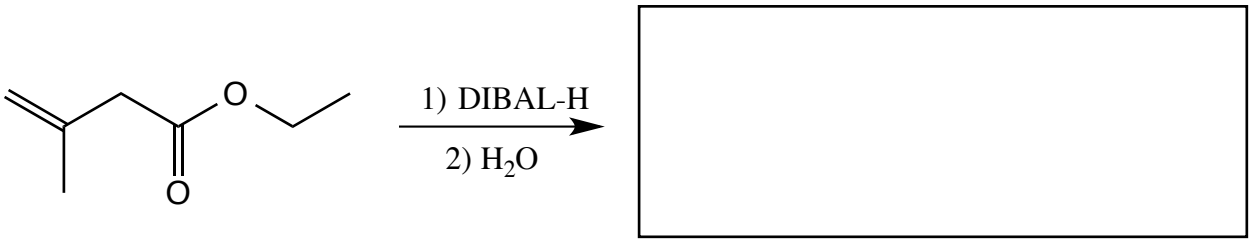

Fill in the box with the product or products that are missing from the following chemical reaction equations. When a racemic mixture is formed, **you must write "racemic" under both structures EVEN THOUGH YOU DREW BOTH STRUCTURES**.

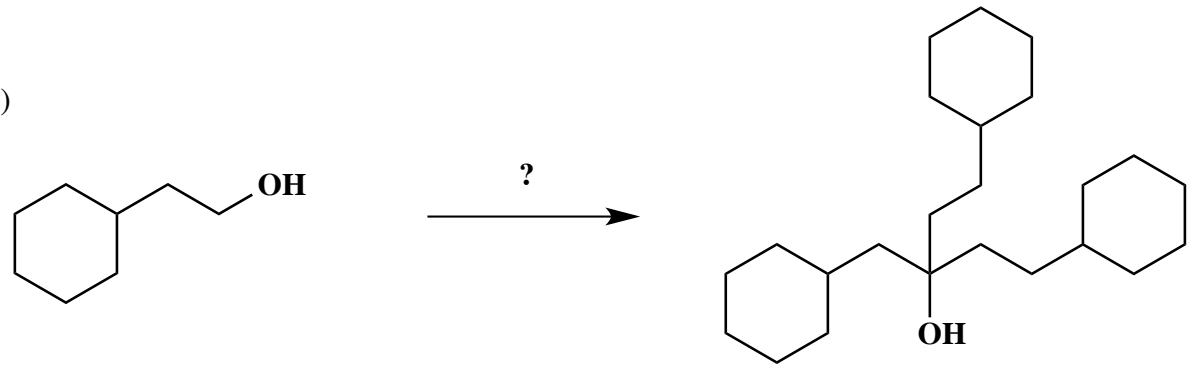

Using any reagents turn the starting material into the indicated product. All carbon atoms must come from the starting material. Draw all molecules synthesized along the way. When it doubt, draw the molecule! Hint: this should look familiar as a homework problem.

All of the carbons of the produce must come from the given starting material.

(13 pts)

Signature_____ Pg 11 _____(13)

17. Using any reagents turn the starting material into the indicated product. All carbon atoms of the product must come from the starting material. Draw all molecules synthesized along the way. When in doubt, draw the molecule! Label all chiral centers with an asterisk (*) and make sure to right "Racemic" where appropriate. Hint: this should look familiar as a homework problem.

Remember, all of the carbons of the product must come from the given starting material.

(13 pts)

B)

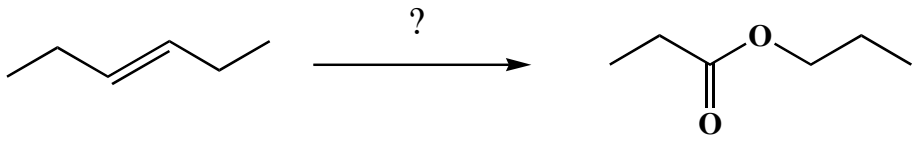